Name : _____

Drawing Shapes

Sheet 2

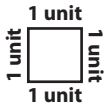

Draw any shape in each grid with the following perimeter.

1) Perimeter = 4 units

2) Perimeter = 20 units

3) Perimeter = 16 units

4) Perimeter = 22 uni

Perimeter = 12 units

7) Perimeter = 10 uni

Perimeter = 8 units

PREVIEW

Gain complete access to the largest collection of worksheets in all subjects!

Members, please log in to download this worksheet.

Not a member? Please sign up to gain complete access.

www.mathworksheets4kids.com

Draw three different shapes with the perimeter 12 units.

10)

11)

12)