Name : _____

Pi Day - Circumference

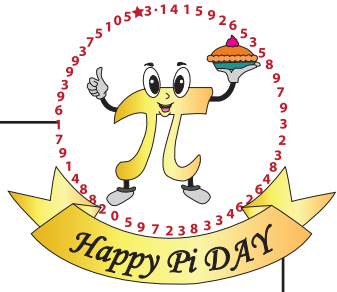

Find the circumference of the assorted pies. Round your answers to the nearest tenth. (Use π = 3.14)

1)

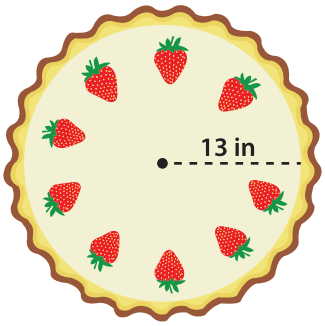

_____

2)

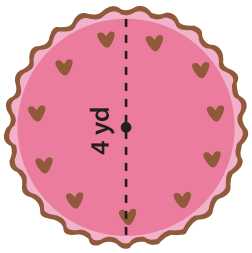

_____

3)

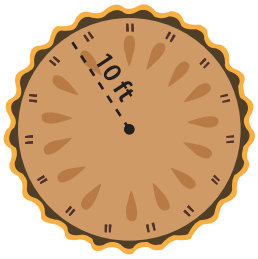

_____

4)

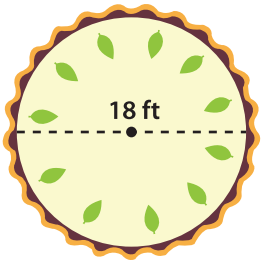

_____

5)

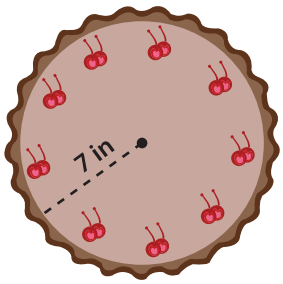

_____

6)

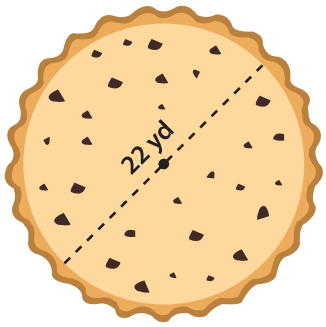

_____

7)

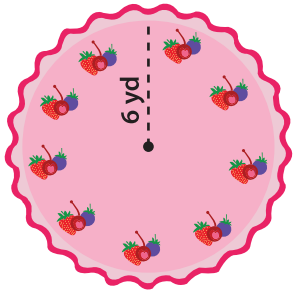

_____

8)

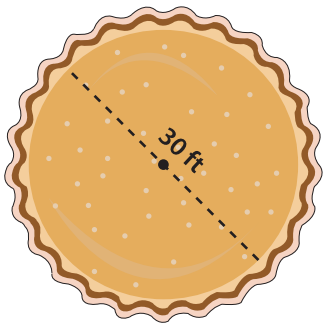

_____

9)

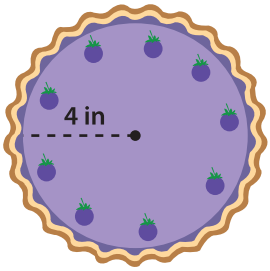

_____