Name : _____

Bundles of Tens and Ones

Sheet 1

The shapes are in groups of tens and ones. Count and write how many in all.

1)

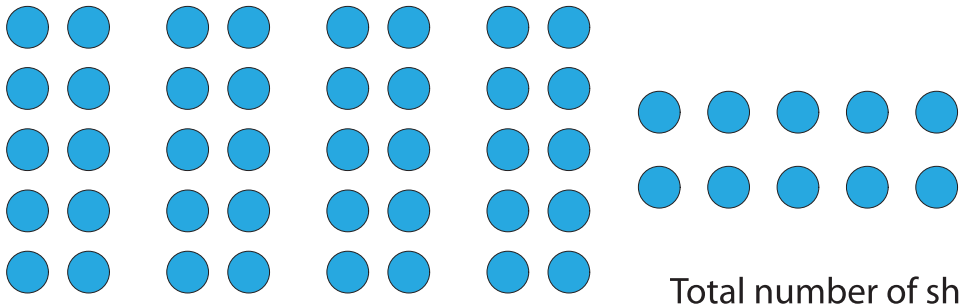

Tens	Ones

Total number of shapes = _____

2)

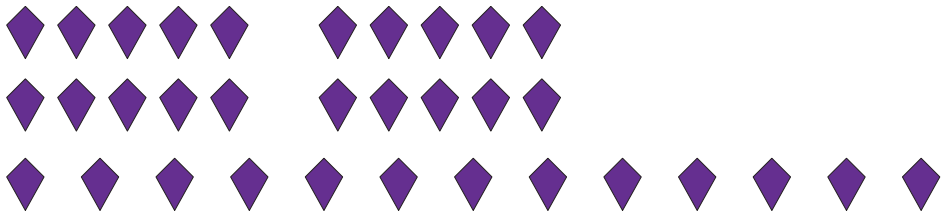

Tens	Ones

Total number of shapes = _____

3)

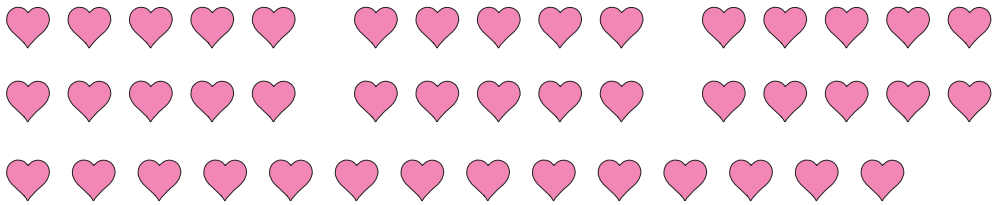

Tens	Ones

Total number of shapes = _____

4)

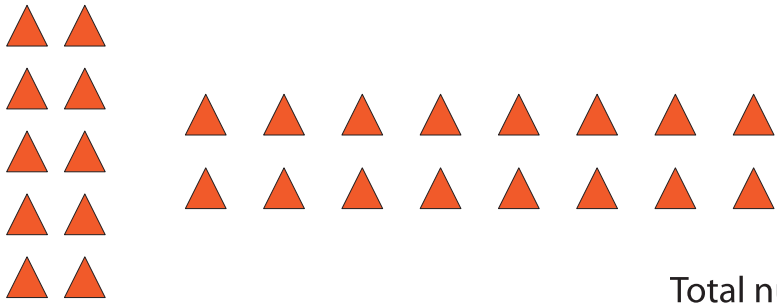

Tens	Ones

Total number of shapes = _____

5)

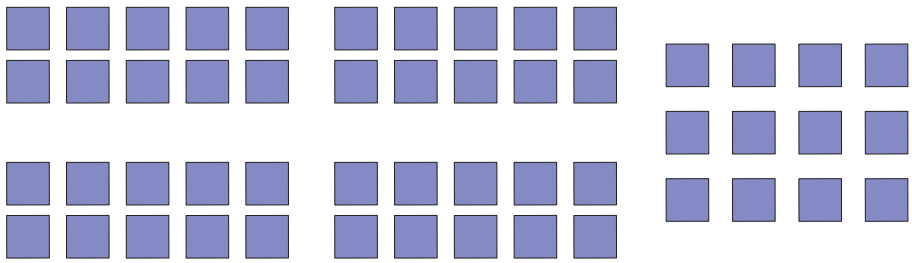

Tens	Ones

Total number of shapes = _____