Name : _____

Up and Down

Observe the position of the monkey in each picture, and check the appropriate options.

1)

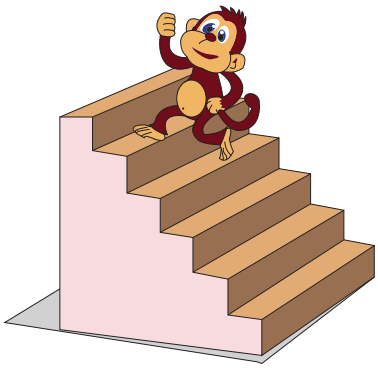

☐ up ☐ down

2)

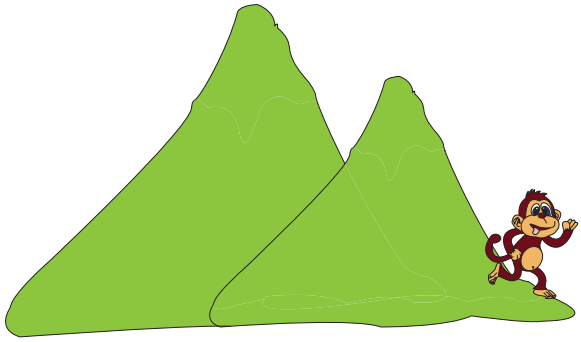

☐ up ☐ down

3)

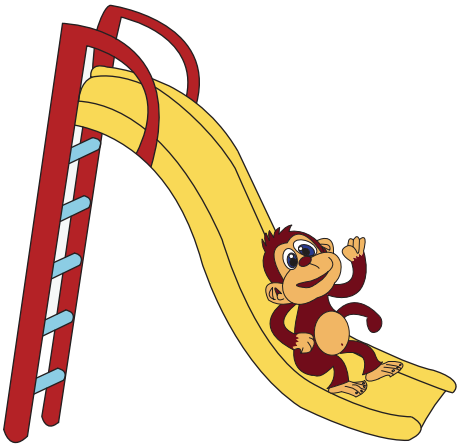

☐ up ☐ down

4)

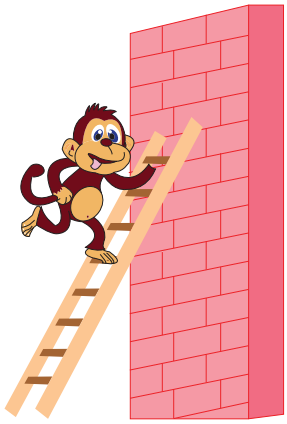

☐ up ☐ down

5)

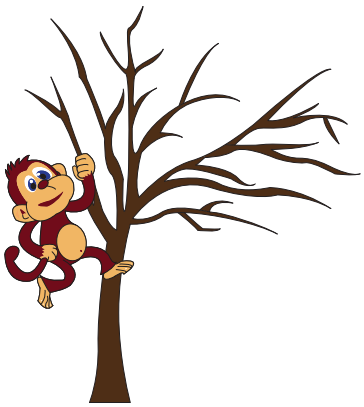

☐ up ☐ down

6)

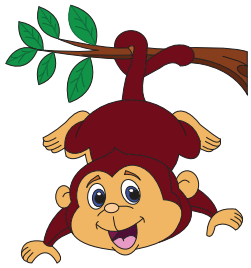

☐ up ☐ down