Name : _____

Commutative Property of Addition

Sheet 1

Write the addition equation represented by each model.

1)

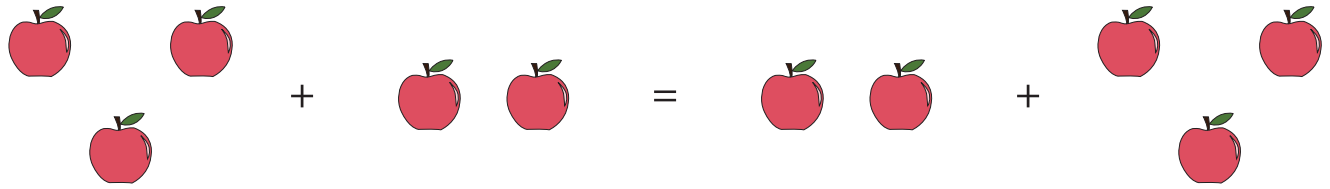

_____ + _____ = _____ + _____

2)

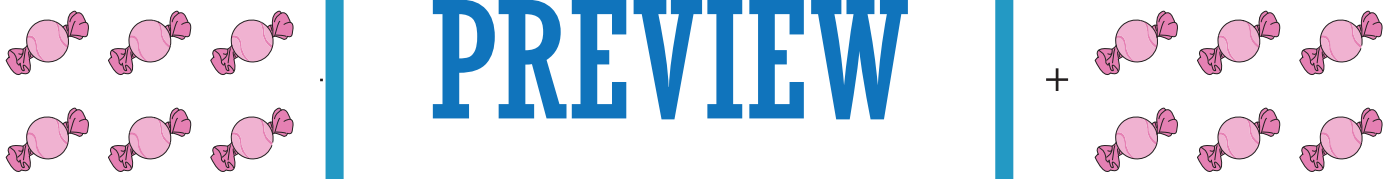

_____ + _____

3)

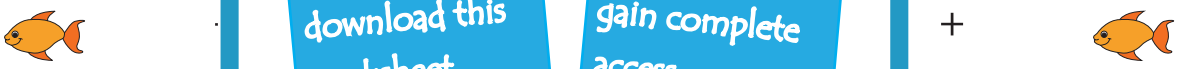

_____ + _____

4)

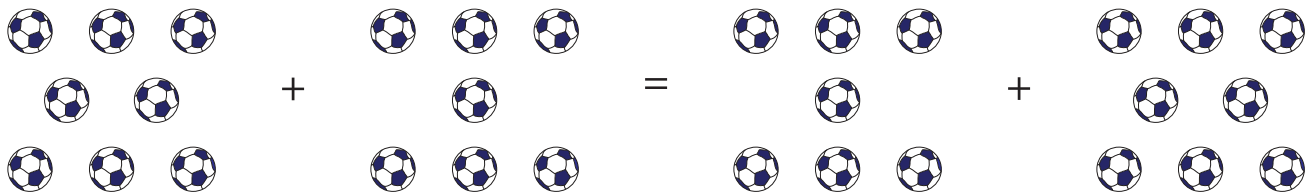

_____ + _____ = _____ + _____

PREVIEW

Gain complete access to the largest collection of worksheets in all subjects!

Members, please log in to download this worksheet.

Not a member? Please sign up to gain complete access.

www.mathworksheets4kids.com