Name : _____

Trapezoids

Sheet 1

A) Find the value of x.

1)

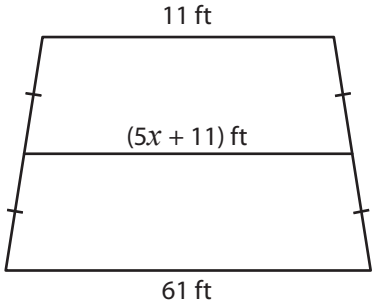

$x =$ _____

2)

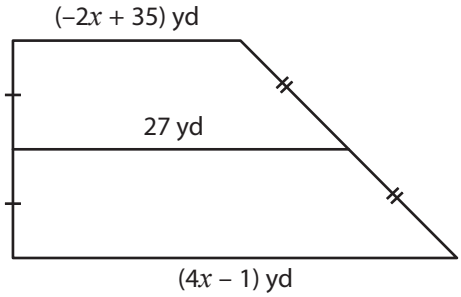

_____

3)

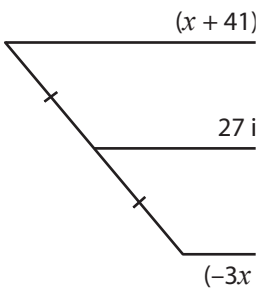

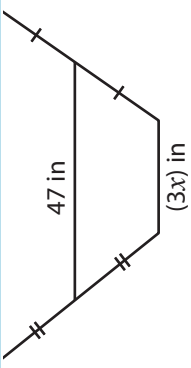

$x =$ _____

_____

B) Solve for x and the

1)

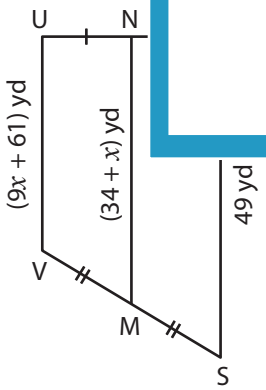

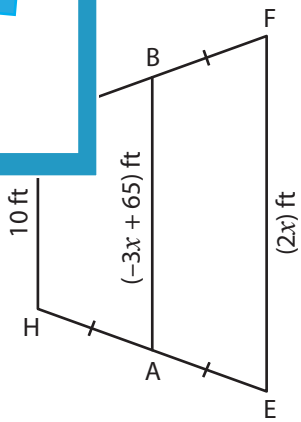

$x =$ _____

$x =$ _____

UV = _____ ; MN = _____

AB = _____ ; EF = _____

PREVIEW

Gain complete access to the largest collection of worksheets in all subjects!

Members, please log in to download this worksheet.

Not a member? Please sign up to gain complete access.

www.mathworksheets4kids.com