Name : _____

Trapezoids

Sheet 1

Name the types of each trapezoid.

1)

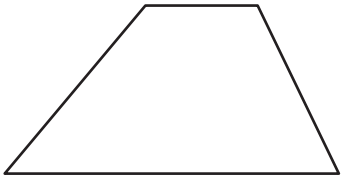

_____

2)

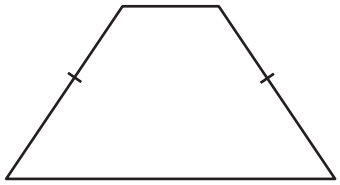

_____

3)

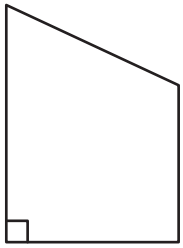

_____

4)

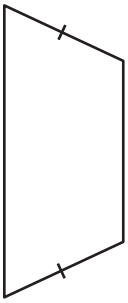

_____

5)

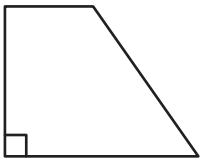

_____

6)

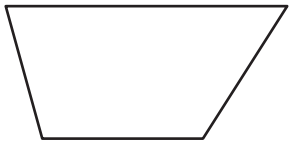

_____

7)

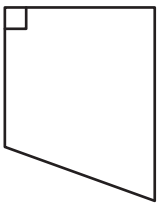

_____

8)

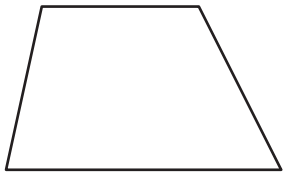

_____

9)

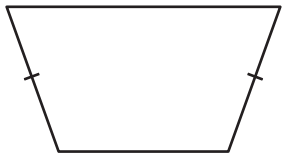

_____

10)

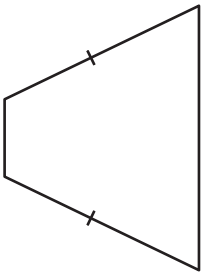

_____

11)

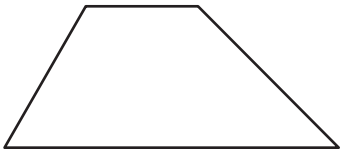

_____

12)

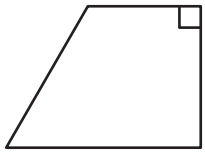

_____