Name : _____

SAME VS DIFFERENT

Sheet 2

Look at the object in section A. Circle the object in section B with the same size.

A B

1)

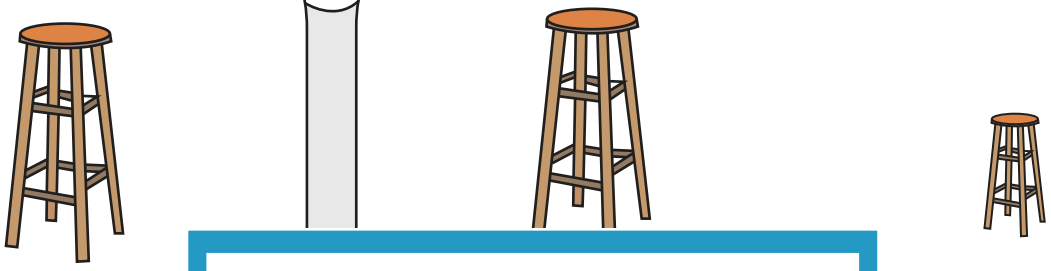

2)

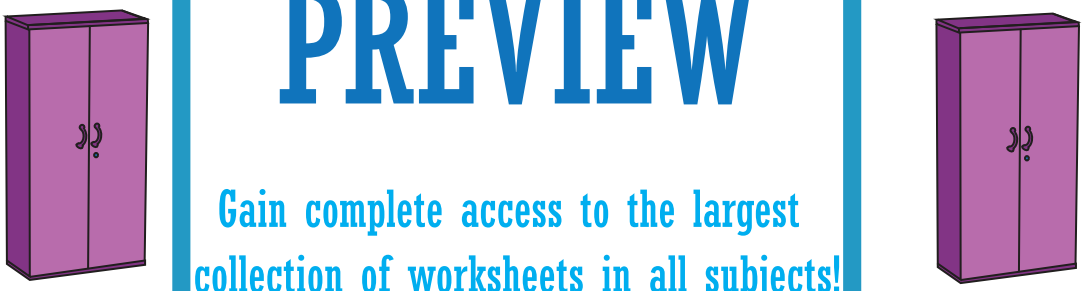

3)

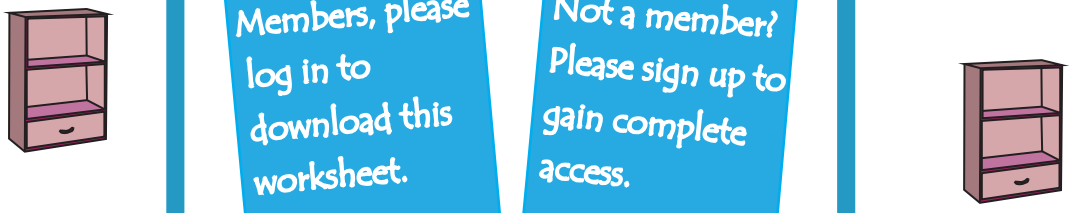

4)

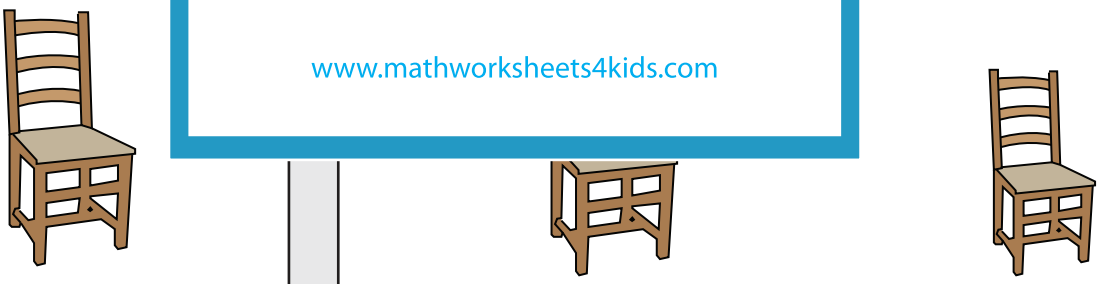

5)

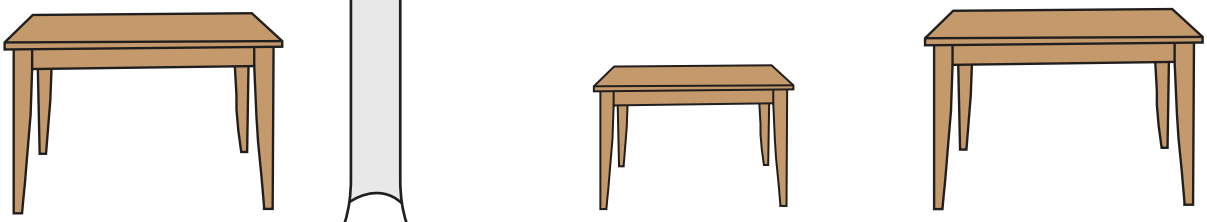

PREVIEW

Gain complete access to the largest collection of worksheets in all subjects!

Members, please log in to download this worksheet.

Not a member? Please sign up to gain complete access.

www.mathworksheets4kids.com