Name : _____

Sides and Vertices

Complete the table.

Shapes	Names	Number of Sides	Number of Vertices
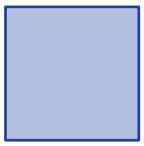			
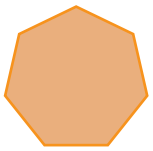			
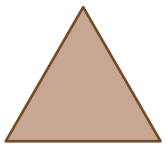			
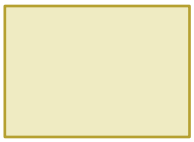			
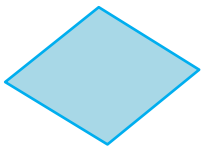			
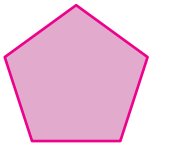			
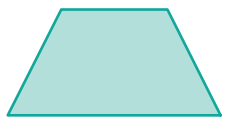			
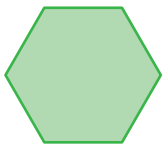			

PREVIEW

Gain complete access to the largest collection of worksheets in all subjects!

Members, please log in to download this worksheet.

Not a member? Please sign up to gain complete access.

www.mathworksheets4kids.com