Name : _____

Skip Counting by 2s

Type 1: S4

Count by 2s, and fill in the missing numbers on each caterpillar.

1)

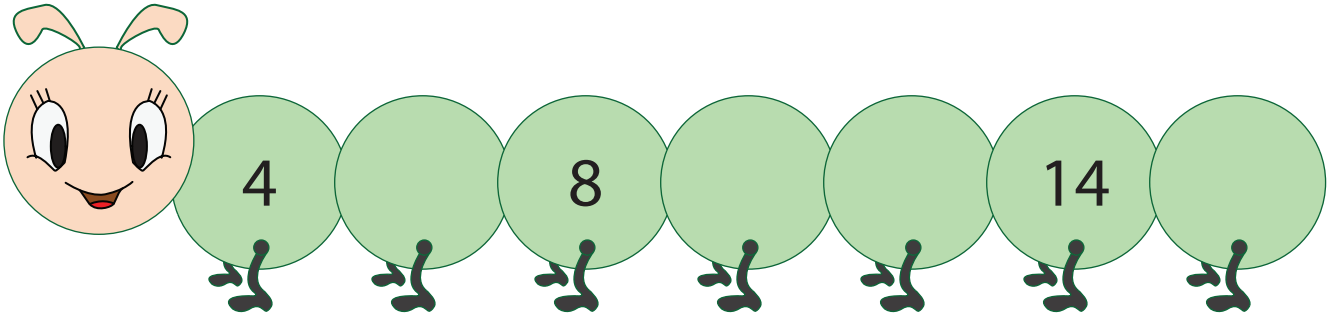

2)

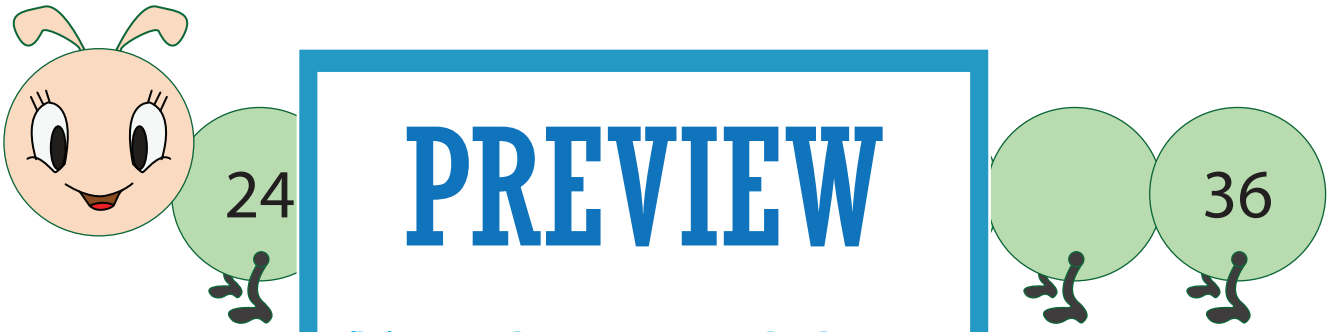

3)

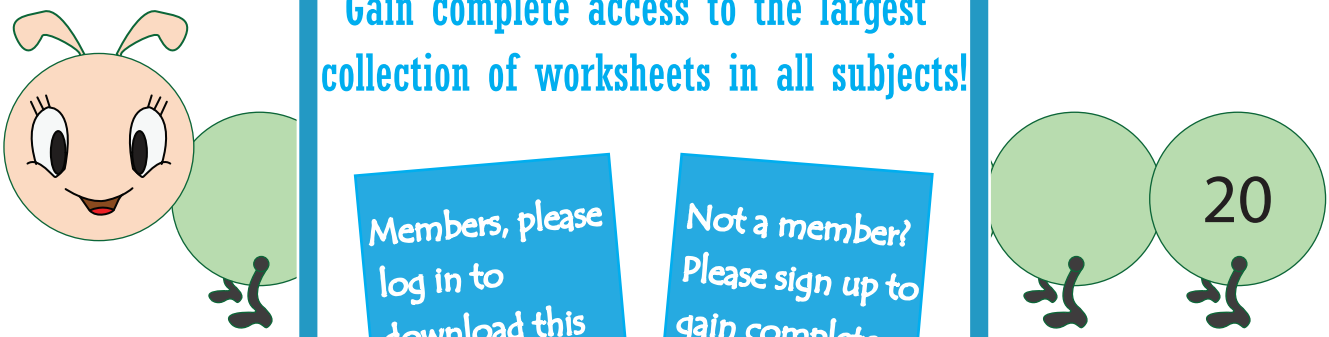

4)

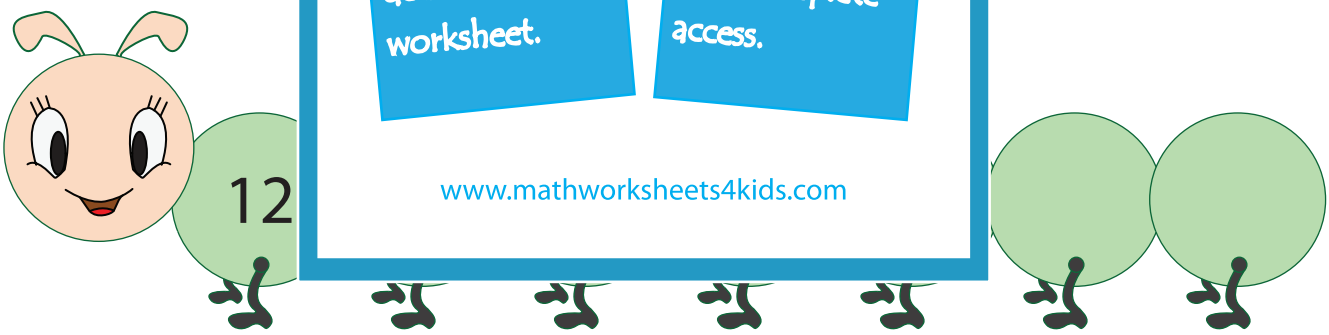

5)

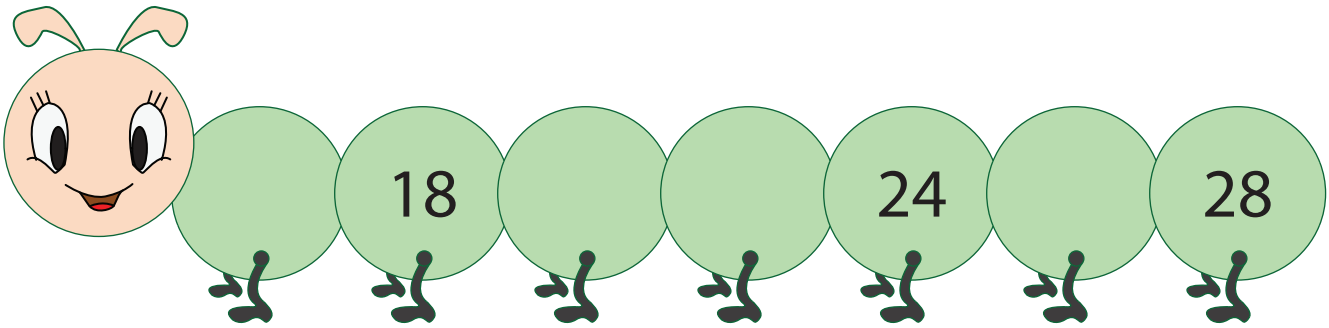

PREVIEW

Gain complete access to the largest collection of worksheets in all subjects!

Members, please log in to download this worksheet.

Not a member? Please sign up to gain complete access.

www.mathworksheets4kids.com