Name : _____

Skip Count - 2s to 10s

Sheet 2

Skip count to fill in the missing numbers.

1 | | 42 | | 48 | 51 | |

2 | 153 | | | | | |

3 | | | | | | 32

4 | | | | | 112 | |

5 | 40 | | | 46 | | 50

PREVIEW

Gain complete access to the largest collection of worksheets in all subjects!

Members, please log in to download this worksheet.

Not a member? Please sign up to gain complete access.

www.mathworksheets4kids.com