Name : _____

Faces, Edges, and Vertices

Complete the table.

Shapes	Number of Faces	Number of Edges	Number of Vertices
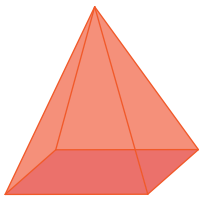 rectangular pyramid			
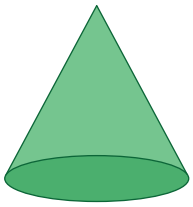 cone			
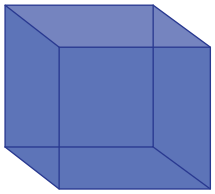 cube			
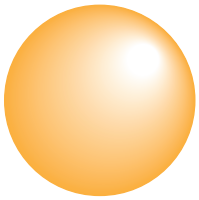 sphere			
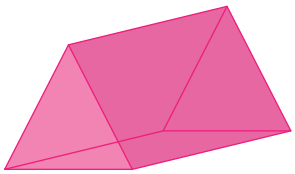 triangular prism			
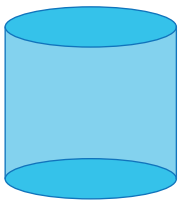 cylinder			