Name : _____

Roll, Slide, & Stack

Write if each 3D shape can roll, slide, or/and stack.

Shape	Roll	Slide	Stack
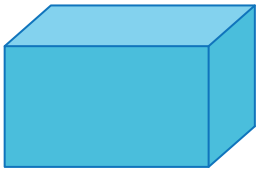 rectangular prism			
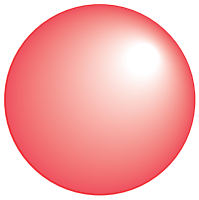 sphere			
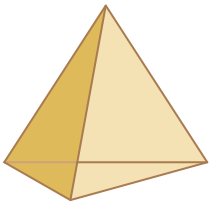 triangular pyramid			
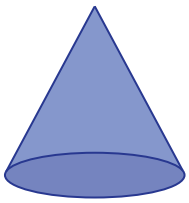 cone			
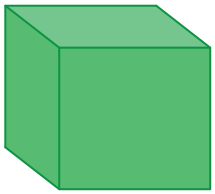 cube			
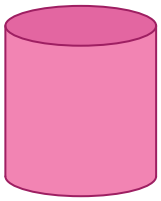 cylinder			