Name : _____ Score : _____

Reflection of Shapes

Sheet 4

Write a rule to describe each reflection.

1)

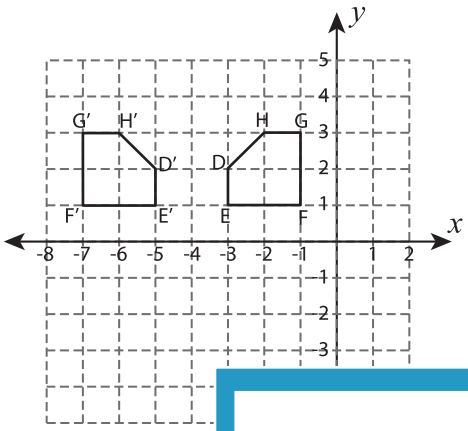

2)

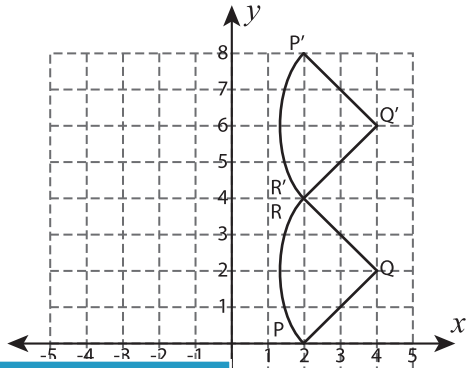

3)

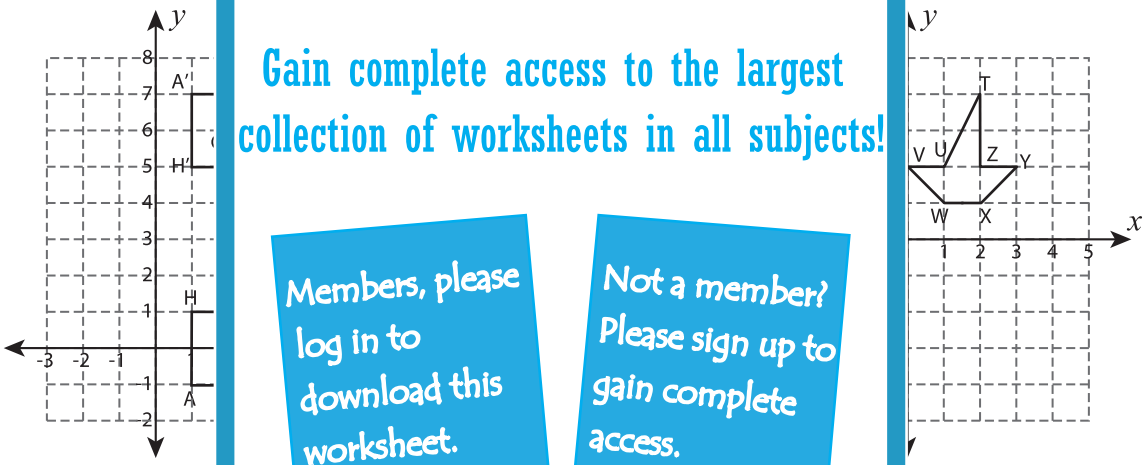

5)

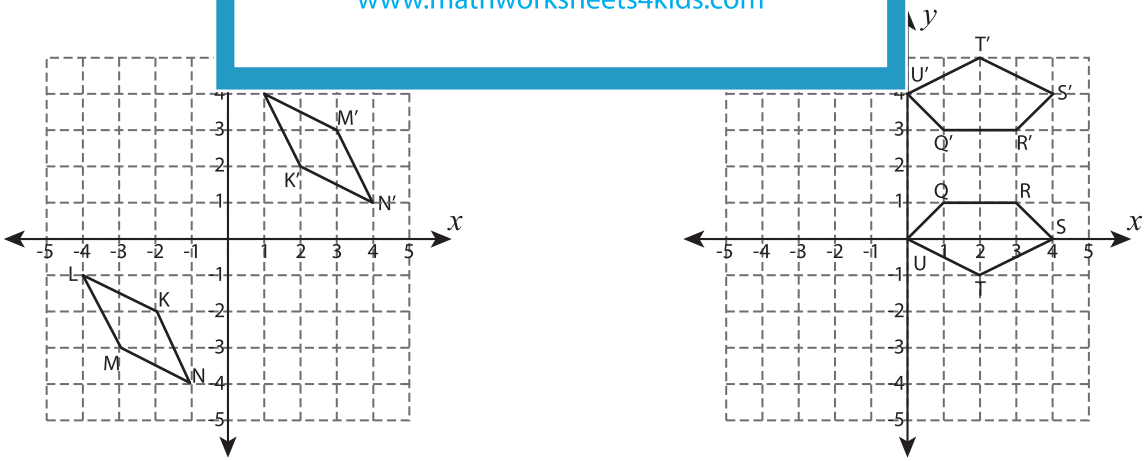

PREVIEW

Gain complete access to the largest collection of worksheets in all subjects!

Members, please log in to download this worksheet.

Not a member? Please sign up to gain complete access.

www.mathworksheets4kids.com