Name : _____

Volume - Composite Shapes

Sheet 2

Find the volume of each shaded region. Round your answer to two decimal places. (use π = 3.14)

1)

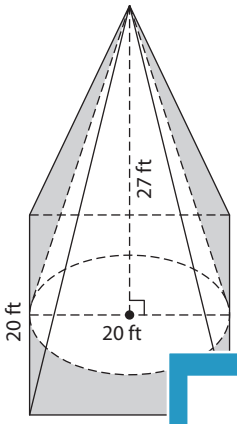

Volume = _____

2)

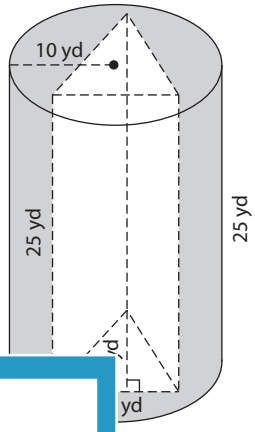

Volume = _____

3)

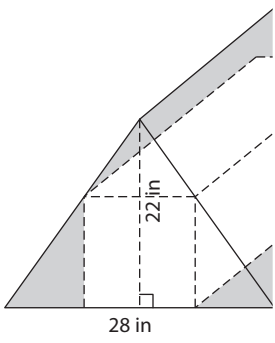

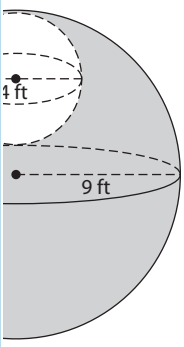

Volume = _____

5)

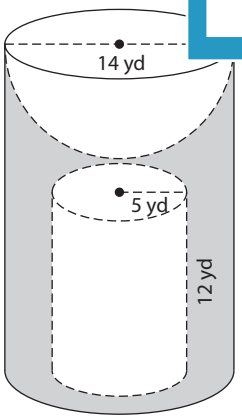

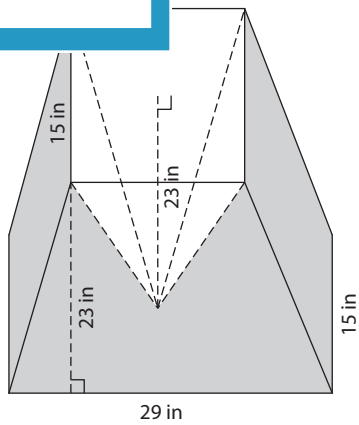

Volume = _____

Volume = _____

PREVIEW

Gain complete access to the largest collection of worksheets in all subjects!

Members, please log in to download this worksheet.

Not a member? Please sign up to gain complete access.

www.mathworksheets4kids.com