Name : _____ Score : _____

ES2

Measuring Weight - Customary Units

Measure the weight of each object.

1)

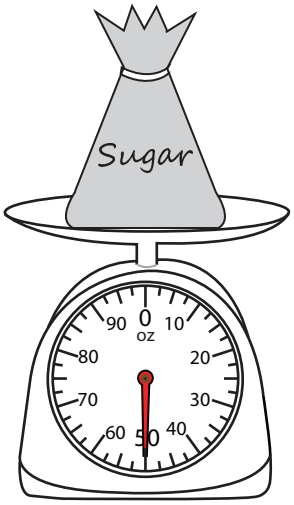

_____

2)

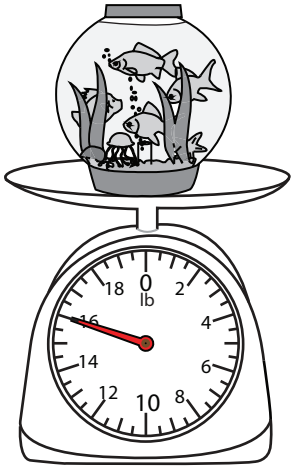

3)

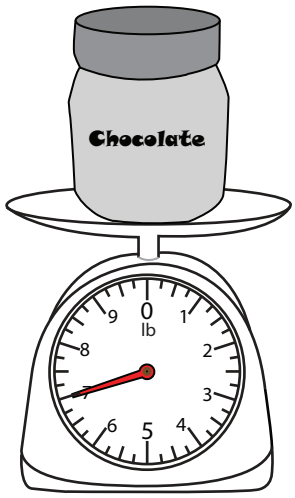

_____ lb

4)

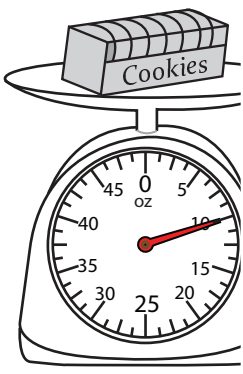

_____ o

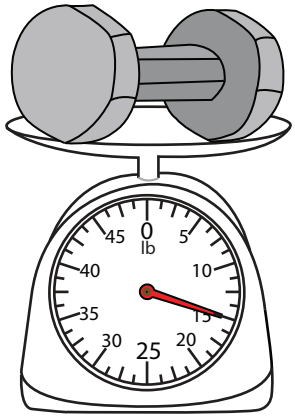

_____ lb

PREVIEW

Gain complete access to the largest collection of worksheets in all subjects!

Members, please log in to download this worksheet.

Not a member? Please sign up to gain complete access.

www.mathworksheets4kids.com

7)

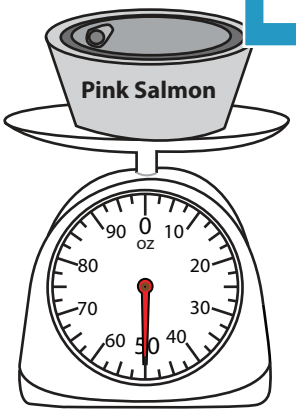

_____ oz

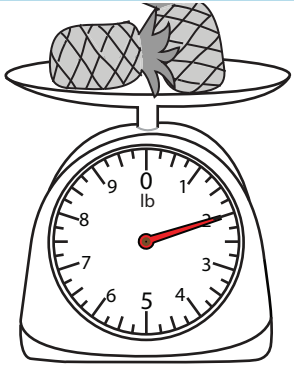

_____ lb

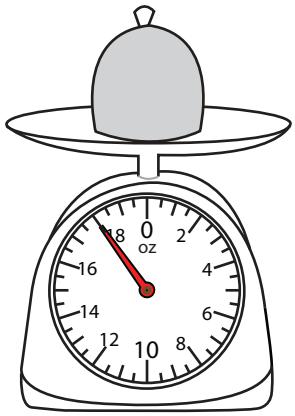

_____ oz

Name : _____ **Answer key** Score : _____

ES2

Measuring Weight - Customary Units

Measure the weight of each object.

1)

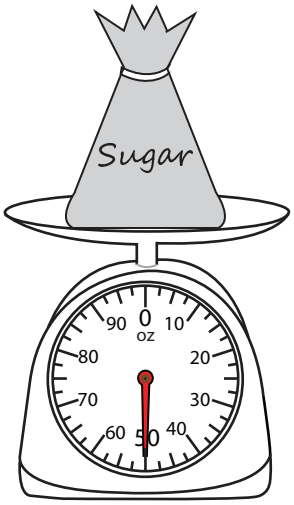

50 _____

2)

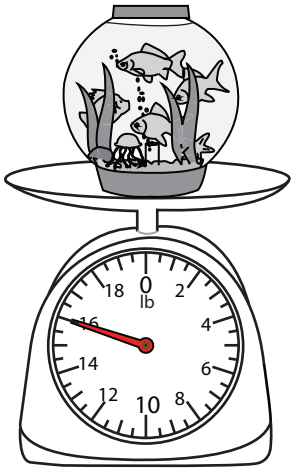

3)

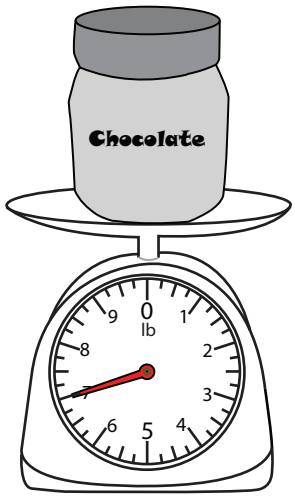

7 _____ lb

4)

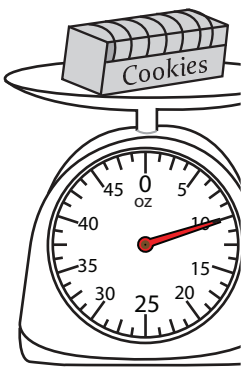

10 _____ o

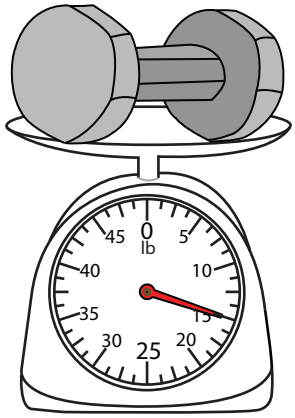

15 _____ lb

PREVIEW

Gain complete access to the largest collection of worksheets in all subjects!

Members, please log in to download this worksheet.

Not a member? Please sign up to gain complete access.

www.mathworksheets4kids.com

7)

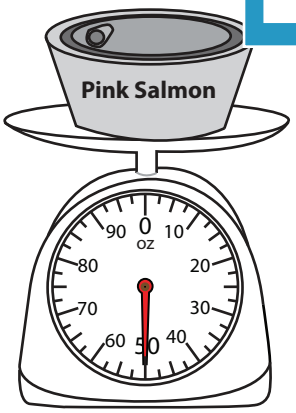

50 _____ oz

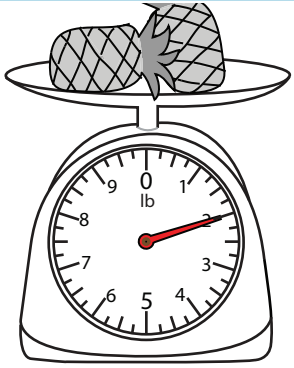

2 _____ lb

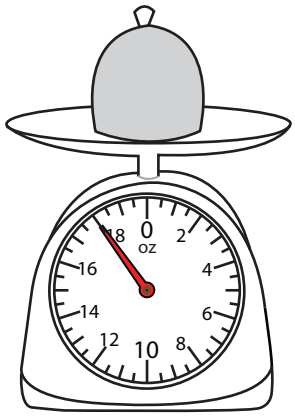

18 _____ oz