Name : _____ Score : _____

DS1

Measuring Weight - Metric Units

Measure the weight of each object.

1)

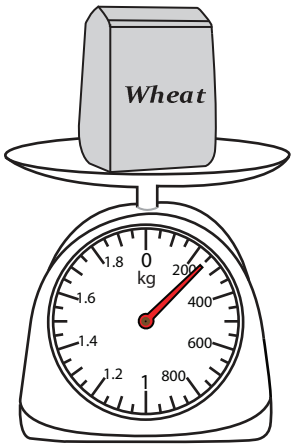

_____

2)

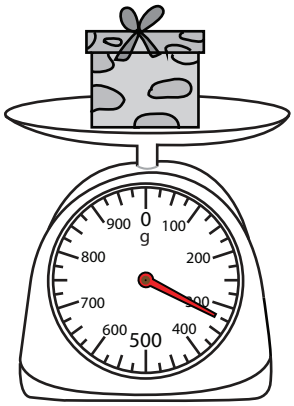

3)

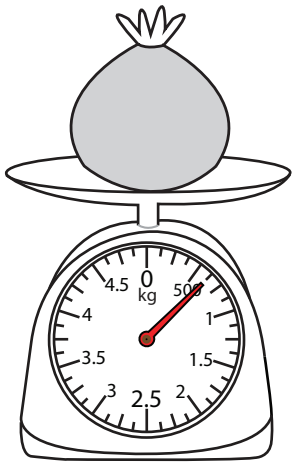

_____ g

4)

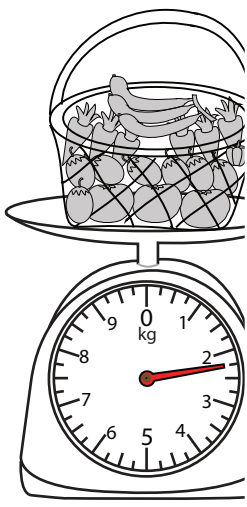

_____

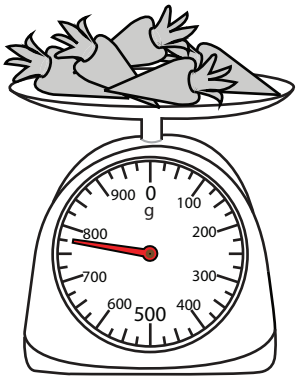

_____ g

7)

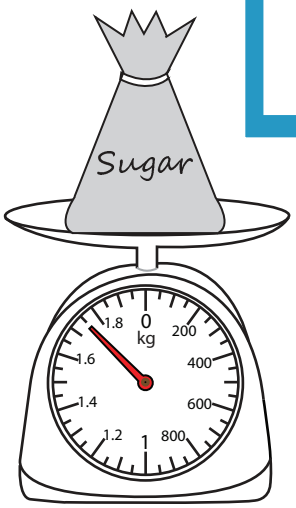

_____ kg

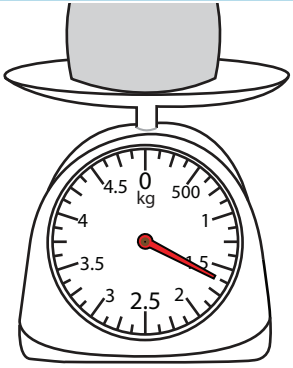

_____ kg

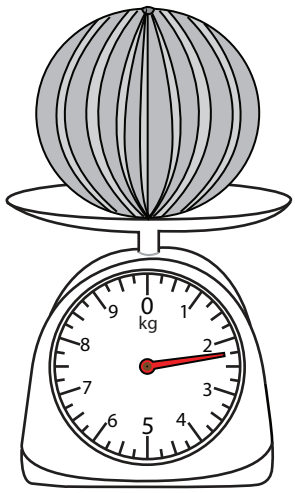

_____ kg

PREVIEW

Gain complete access to the largest collection of worksheets in all subjects!

Members, please log in to download this worksheet.

Not a member? Please sign up to gain complete access.

www.mathworksheets4kids.com

Name : _____ **Answer key** Score : _____

DS1

Measuring Weight - Metric Units

Measure the weight of each object.

1)

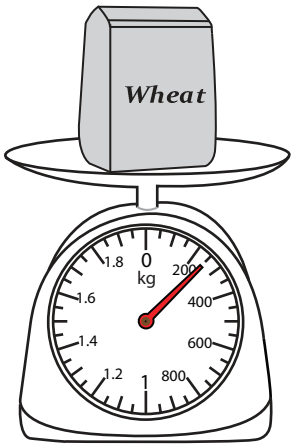

250

2)

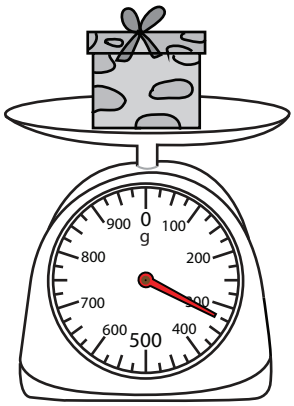

3)

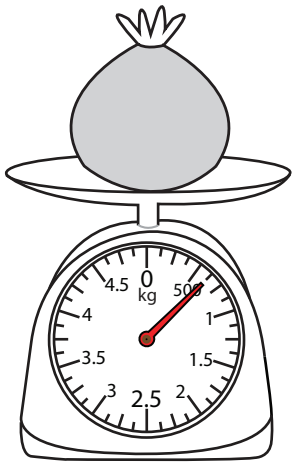

625 g

4)

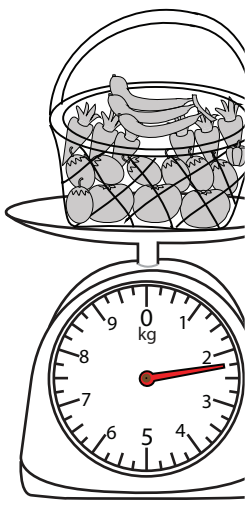

2.25

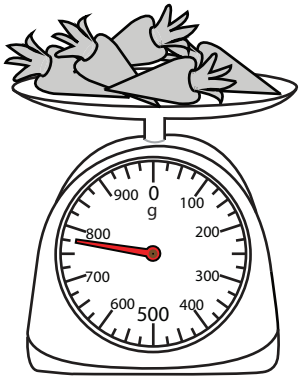

775 g

7)

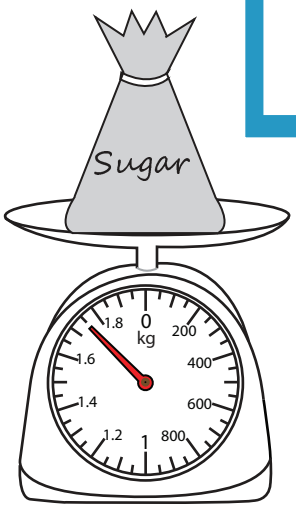

1.75 kg

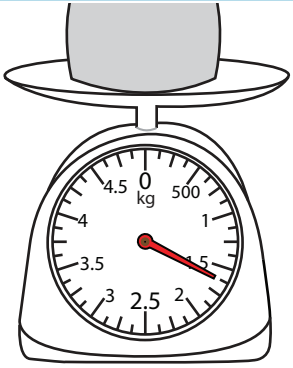

1.625 kg

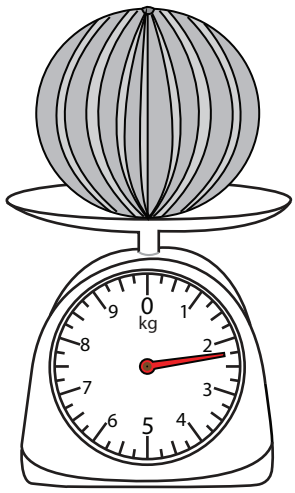

2.25 kg

PREVIEW

Gain complete access to the largest collection of worksheets in all subjects!

Members, please log in to download this worksheet.

Not a member? Please sign up to gain complete access.

www.mathworksheets4kids.com