Name : _____ Score : _____

MS1

Measuring Weight - Metric Units

Measure the weight of each object.

1)

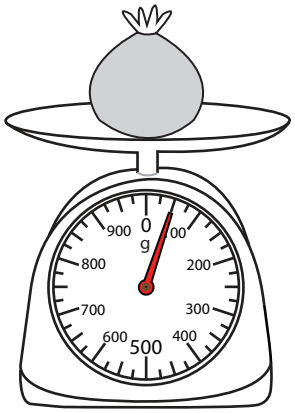

_____

2)

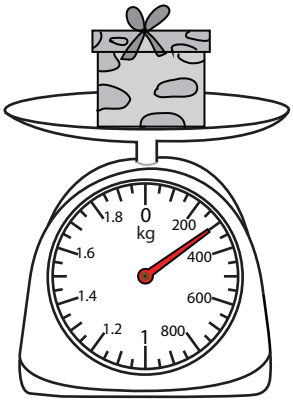

3)

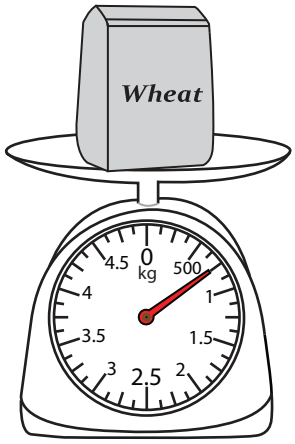

_____ g

4)

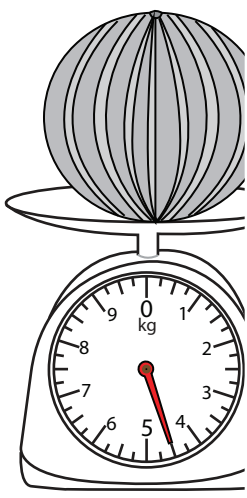

_____

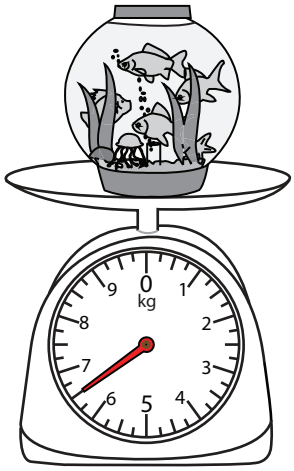

_____ kg

PREVIEW

Gain complete access to the largest collection of worksheets in all subjects!

Members, please log in to download this worksheet.

Not a member? Please sign up to gain complete access.

www.mathworksheets4kids.com

7)

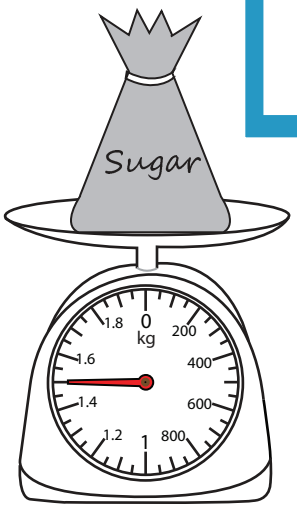

_____ kg

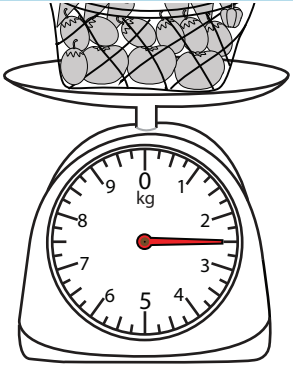

_____ kg

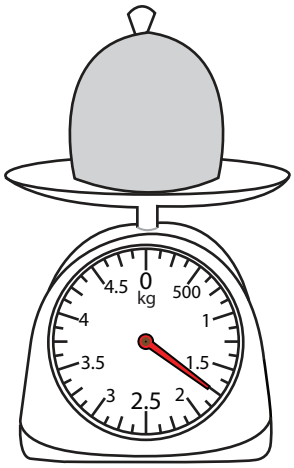

_____ kg

Name : _____ **Answer key** Score : _____

MS1

Measuring Weight - Metric Units

Measure the weight of each object.

1)

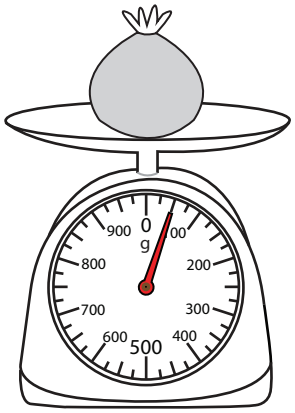

50

2)

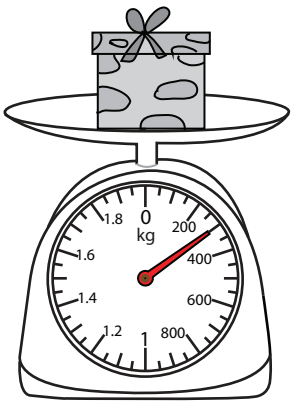

3)

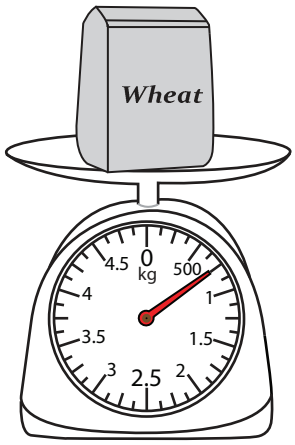

750 g

4)

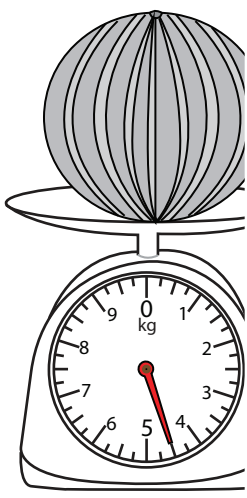

4.5 k

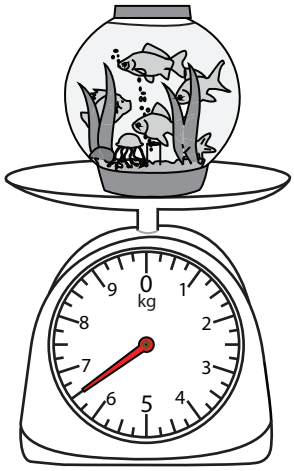

6.5 kg

PREVIEW

Gain complete access to the largest collection of worksheets in all subjects!

Members, please log in to download this worksheet.

Not a member? Please sign up to gain complete access.

www.mathworksheets4kids.com

7)

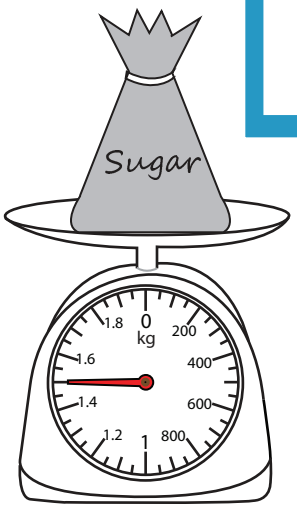

1.5 kg

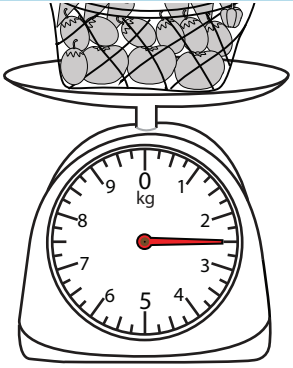

2.5 kg

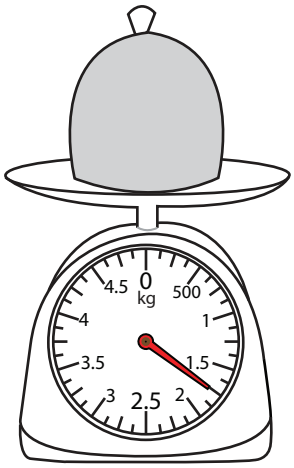

1.75 kg