Name : _____ Score : _____

ES2

Weight Calculation - Customary Units

Calculate the weight.

1) 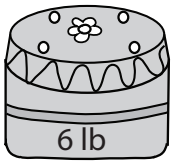

= 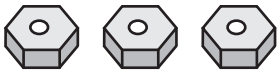

Weight of each 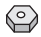 = _____ lb

2) 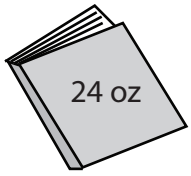

= 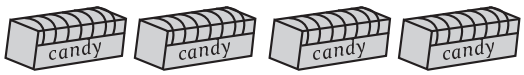

Weight of each 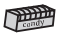 = _____ oz

3) 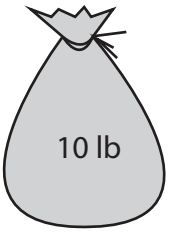

= 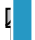

ch 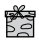 = _____ lb

4) 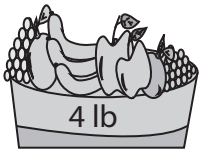

= 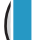

ch 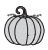 = _____ lb

5) 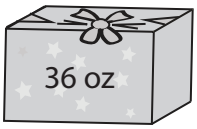

= 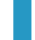

ch 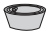 = _____ oz

6) 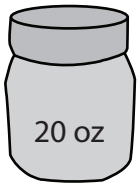

= 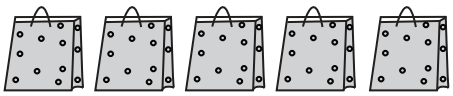

Weight of each 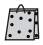 = _____ oz

7) 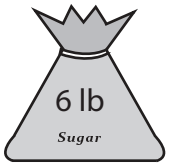

= 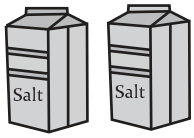

Weight of each 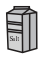 = _____ lb

PREVIEW

Gain complete access to the largest collection of worksheets in all subjects!

Members, please log in to download this worksheet.

Not a member? Please sign up to gain complete access.

www.mathworksheets4kids.com

Name : _____ Score : _____

Answer key

ES2

Weight Calculation - Customary Units

Calculate the weight.

1) 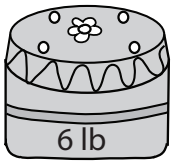

= 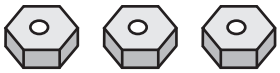

Weight of each 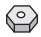 = **2** lb

2) 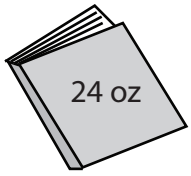

= 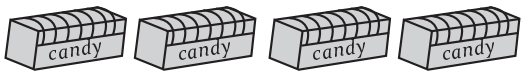

Weight of each 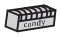 = **6** oz

3) 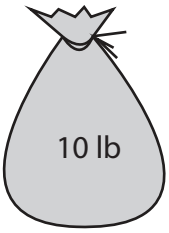

= 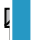

ch 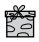 = **5** lb

4) 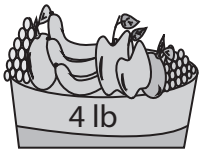

= 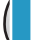

ch 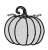 = **2** lb

5) 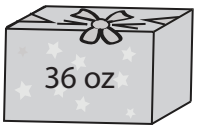

= 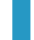

ch 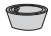 = **9** oz

6) 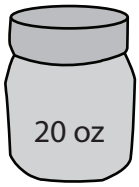

= 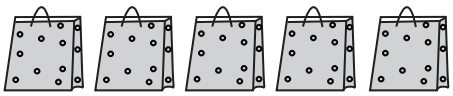

Weight of each 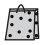 = **4** oz

7) 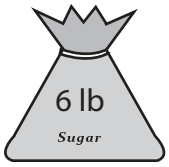

= 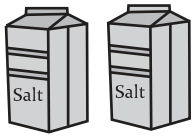

Weight of each 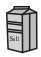 = **3** lb

PREVIEW

Gain complete access to the largest collection of worksheets in all subjects!

Members, please log in to download this worksheet.

Not a member? Please sign up to gain complete access.

www.mathworksheets4kids.com