Name : _____ Score : _____

ES3

Weight Calculation - Metric Units

Calculate the weight.

1) 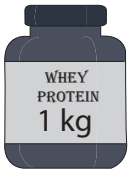

= 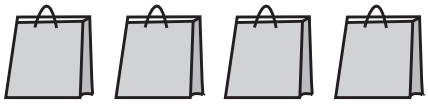

Weight of each 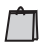 = _____g

2) 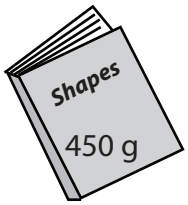

= 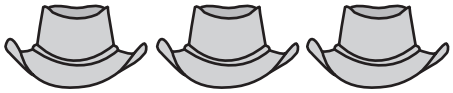

Weight of each 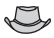 = _____g

3) 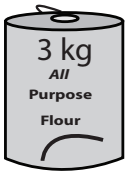

= (

ch 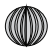 = _____kg

4) 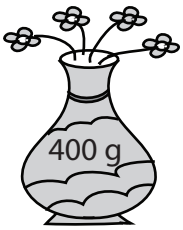

= [

ch 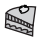 = _____g

5) 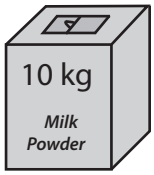

= (

ch 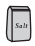 = _____kg

6) 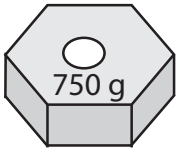

= 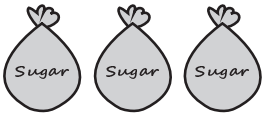

Weight of each 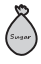 = _____g

7) 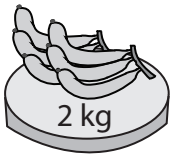

= 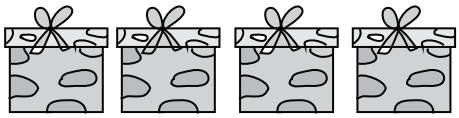

Weight of each 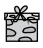 = _____g

PREVIEW

Gain complete access to the largest collection of worksheets in all subjects!

Members, please log in to download this worksheet.

Not a member? Please sign up to gain complete access.

www.mathworksheets4kids.com

Name : _____ Score : _____

Answer key

ES3

Weight Calculation - Metric Units

Calculate the weight.

1) 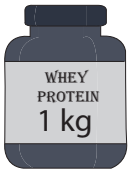

= 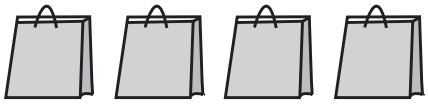

Weight of each 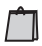 = 250 g

2) 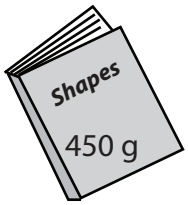

= 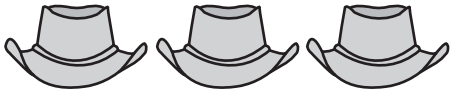

Weight of each 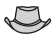 = 150 g

3) 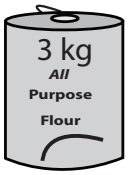

= (

ch 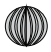 = $1\frac{1}{2}$ kg

4) 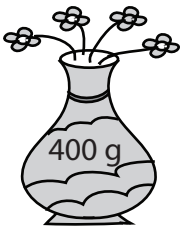

= [

ch 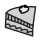 = 100 g

5) 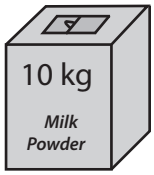

= [

ch 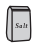 = 2 kg

6) 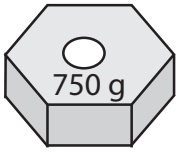

= 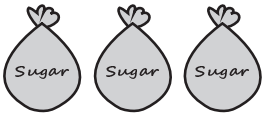

Weight of each 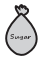 = 250 g

7) 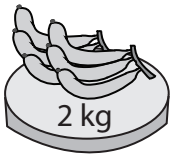

= 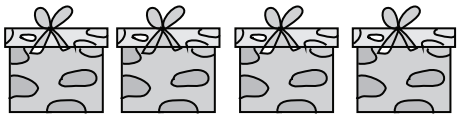

Weight of each 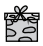 = 500 g

PREVIEW

Gain complete access to the largest collection of worksheets in all subjects!

Members, please log in to download this worksheet.

Not a member? Please sign up to gain complete access.

www.mathworksheets4kids.com