2nd Grade Geometry

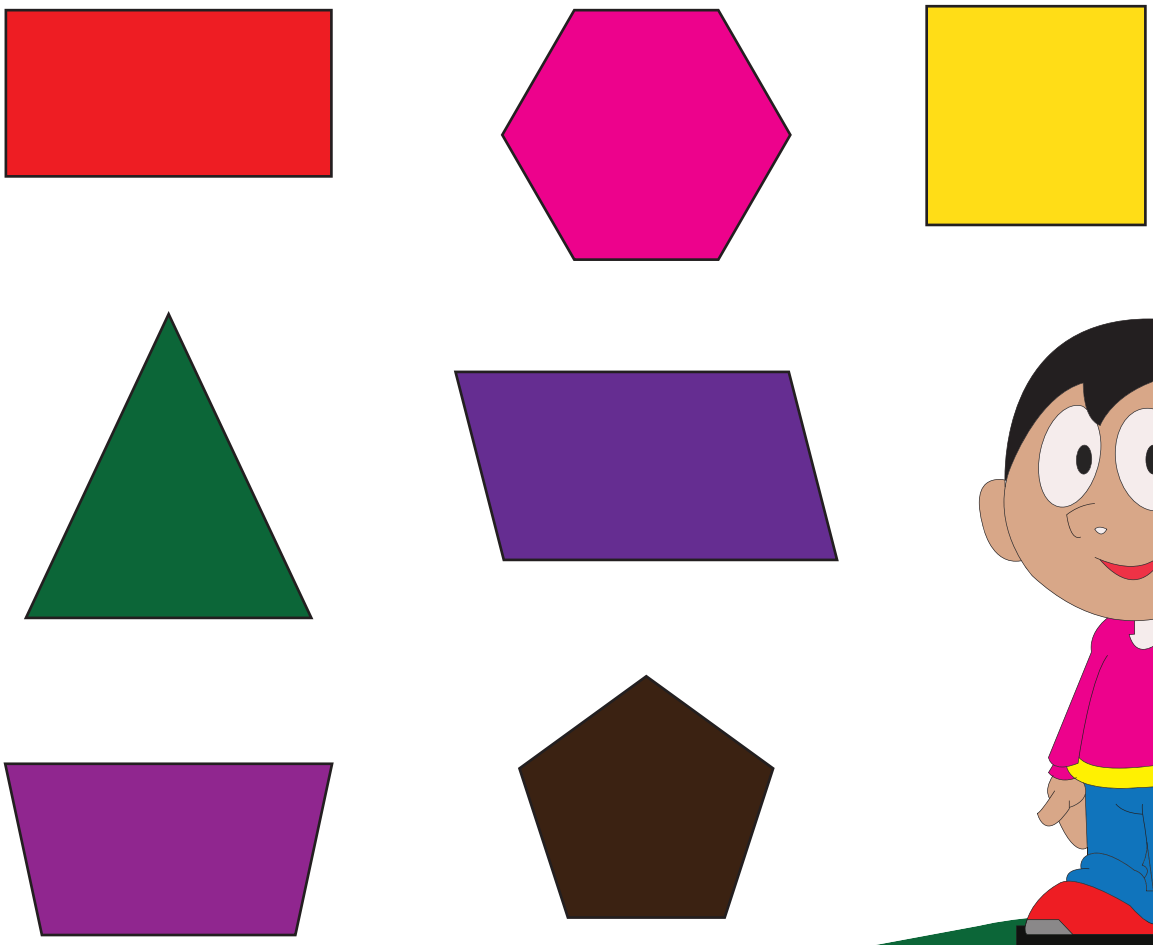

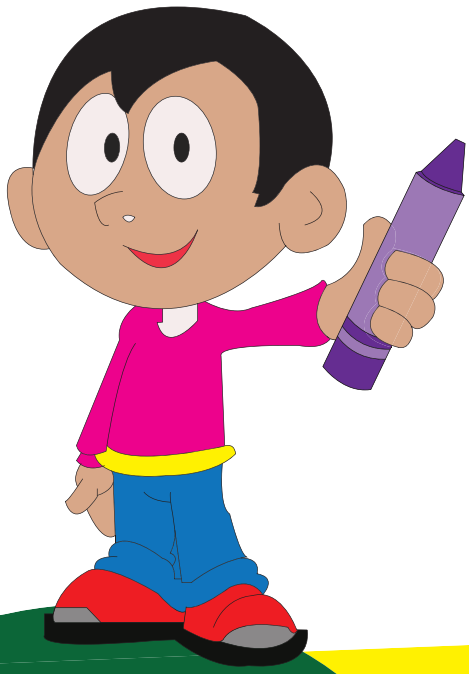

MathWorksheets4Kids.com

Workbook I

Quadrilaterals

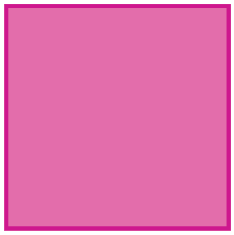

Square

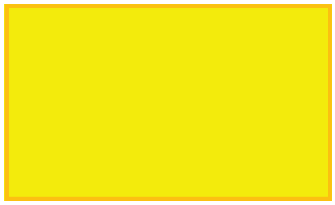

Rectangle

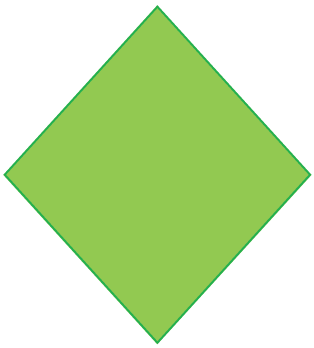

Diamond

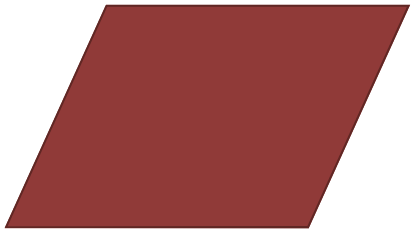

Parallelogram

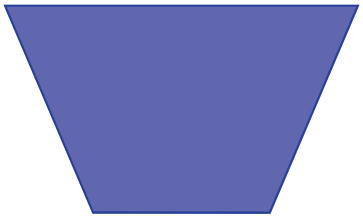

Trapezoid

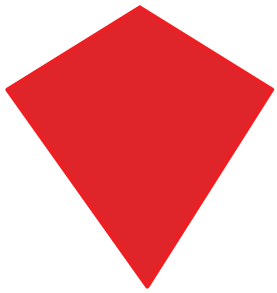

Kite

© mathworksheets4kids.com

Polygons

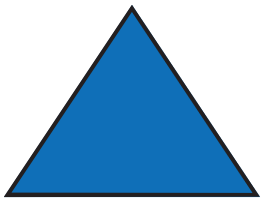

Triangle

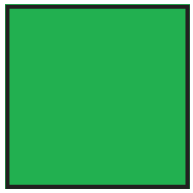

Square

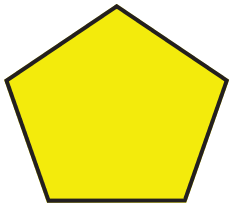

Pentagon

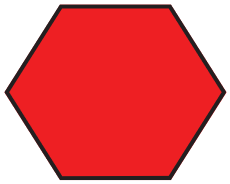

Hexagon

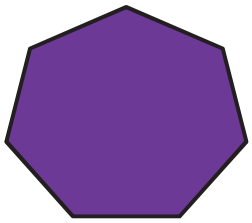

Heptagon

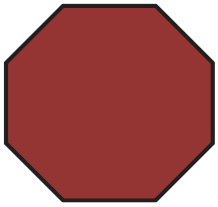

Octagon

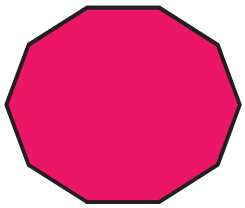

Decagon

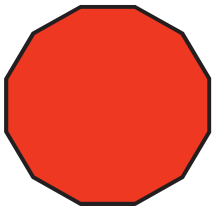

Dodecagon

© mathworksheets4kids.com

Shapes

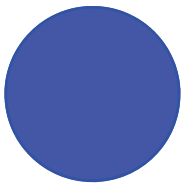

Circle

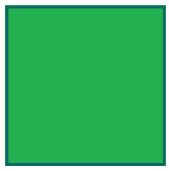

Square

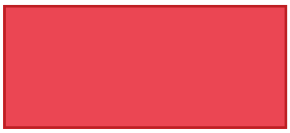

Rectangle

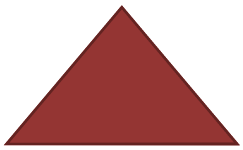

Triangle

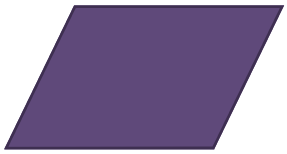

Parallelogram

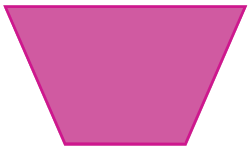

Trapezoid

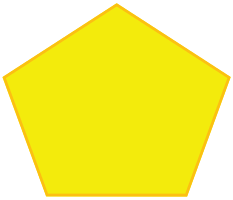

Pentagon

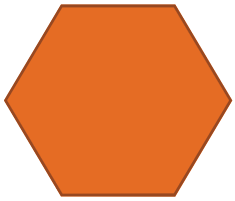

Hexagon

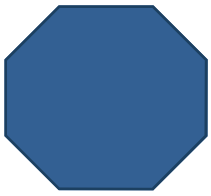

Octagon

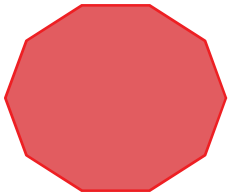

Decagon

© mathworksheets4kids.com

Coloring Shapes

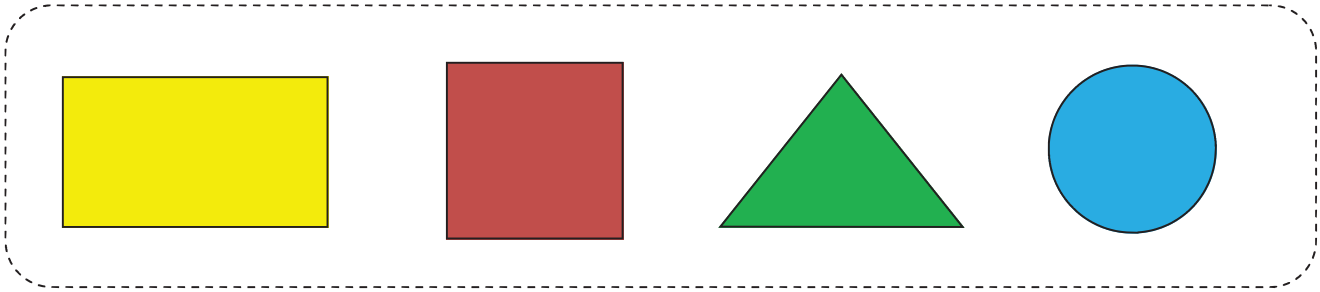

Color the shapes:

Color the rectangles yellow, color the squares brown, color the triangles green and color the circles blue.

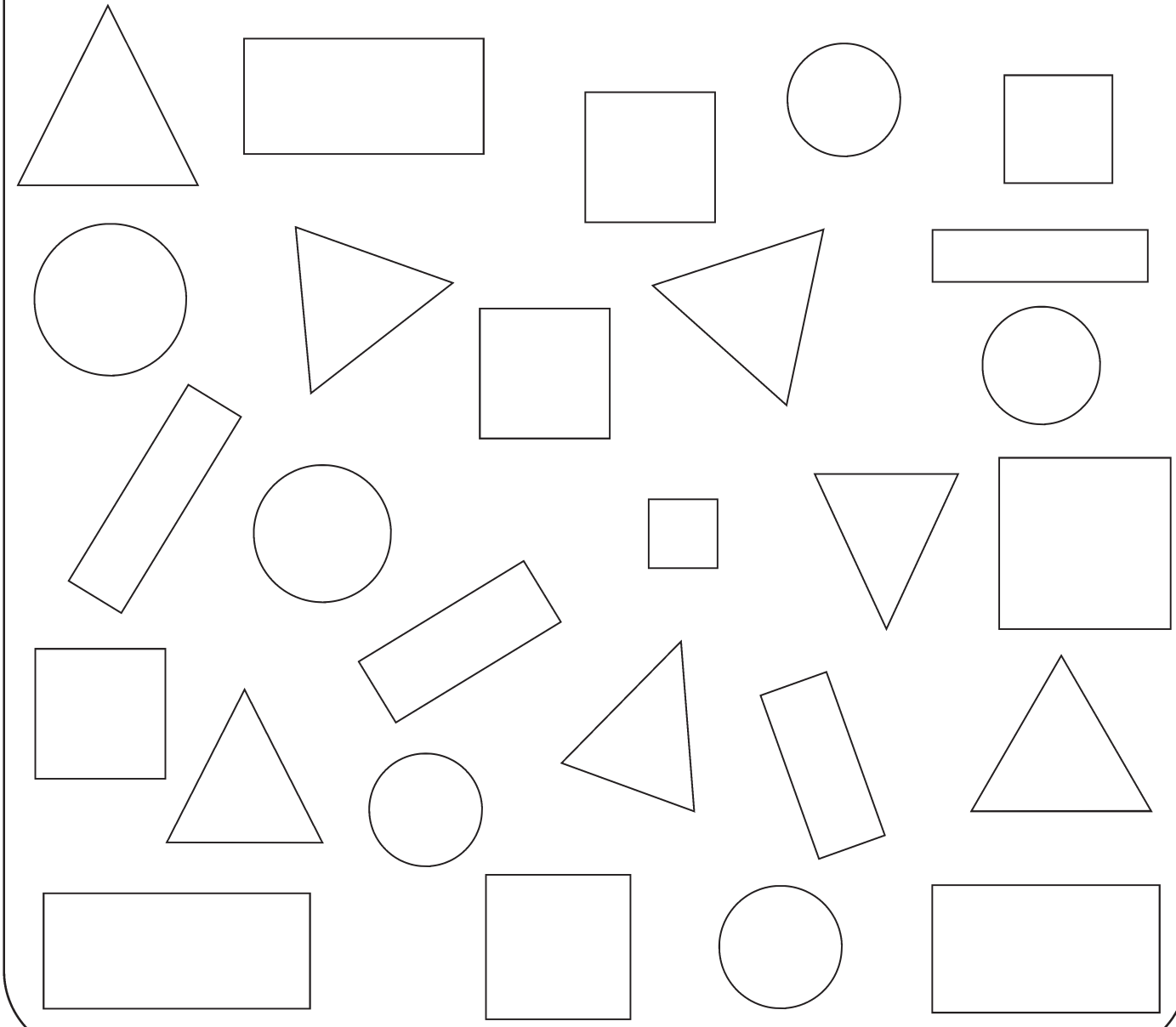

Pages 5 to 11 are available only for members.

Subscribe to unlock 200+ math workbooks and 40,000+ worksheets in all subjects.

Scroll down for additional free pages.

Identifying Polygons

Write **polygon** or **not a polygon**.

1) 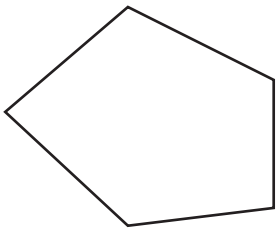

2) 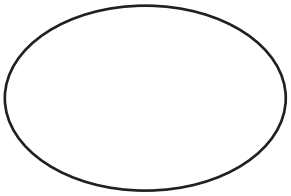

3) 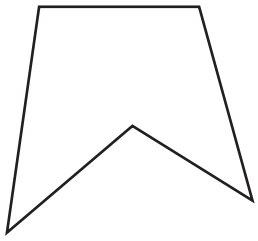

4) 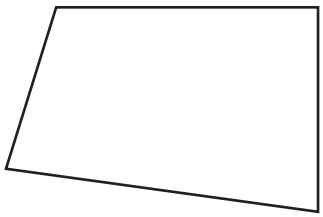

5) 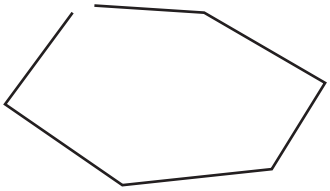

6) 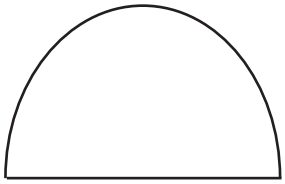

7) 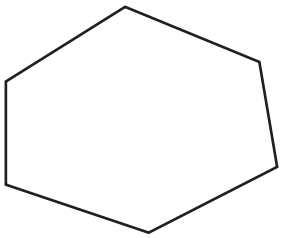

8) 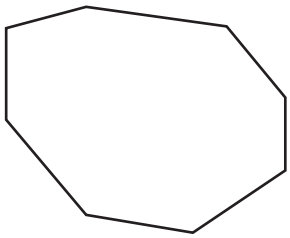

9) 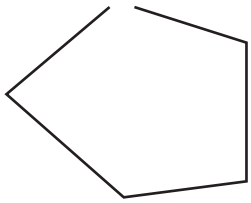

10) 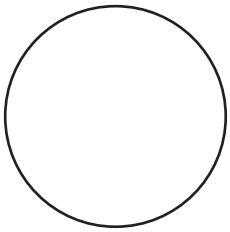

11) 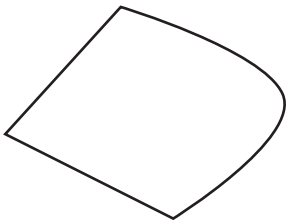

12) 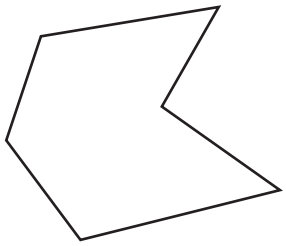

© mathworksheets4kids.com

Polygon - Types

Fill up the blanks.

1)

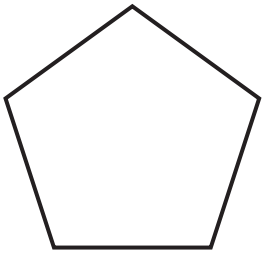

Number of sides _____

Polygon type _____

2)

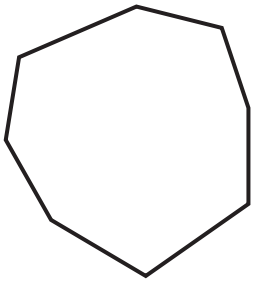

Number of sides _____

Polygon type _____

3)

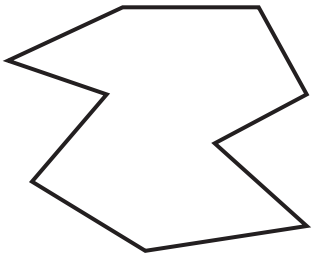

Number of sides _____

Polygon type _____

4)

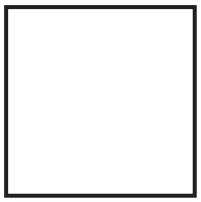

Number of sides _____

Polygon type _____

5)

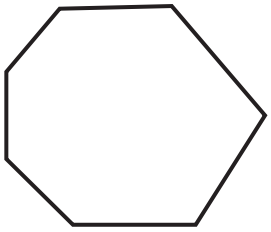

Number of sides _____

Polygon type _____

6)

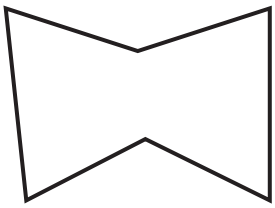

Number of sides _____

Polygon type _____

7)

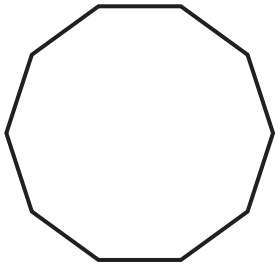

Number of sides _____

Polygon type _____

8)

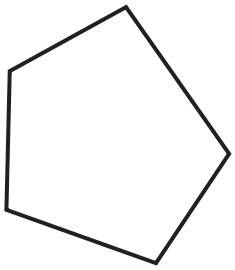

Number of sides _____

Polygon type _____

9)

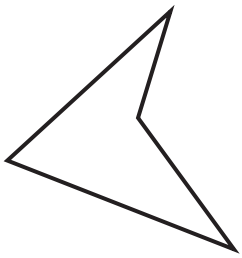

Number of sides _____

Polygon type _____

10)

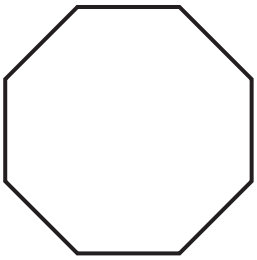

Number of sides _____

Polygon type _____

© mathworksheets4kids.com

What Fraction of Boxes Filled with Colors?

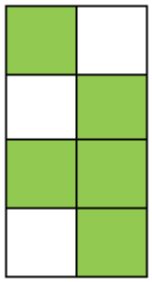

Fraction: _____

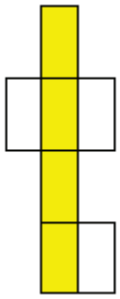

Fraction: _____

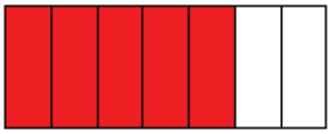

Fraction: _____

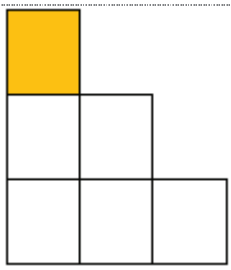

Fraction: _____

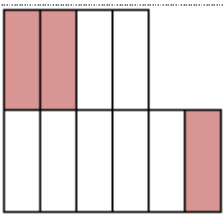

Fraction: _____

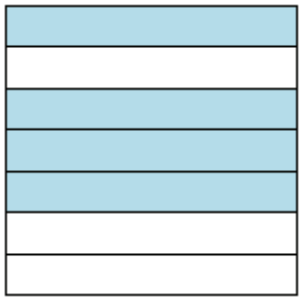

Fraction: _____

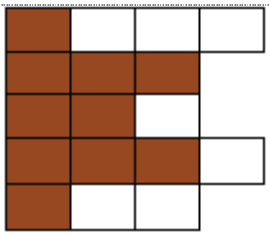

Fraction: _____

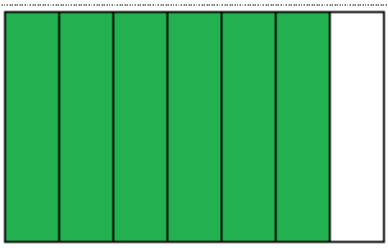

Fraction: _____

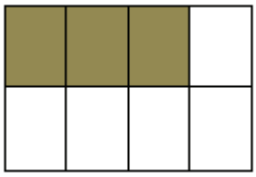

Fraction: _____

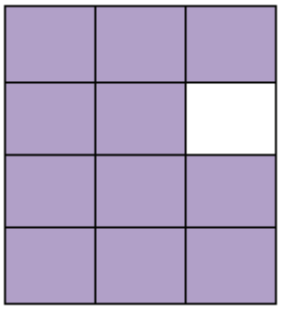

Fraction: _____

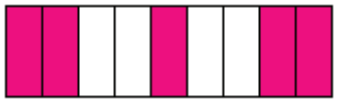

Fraction: _____

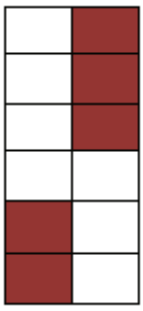

Fraction: _____