Name : _____ Score : _____

Base Ten Blocks

Sheet 3

1)

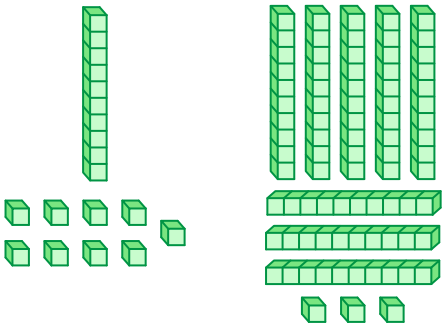

☐ + ☐ = ☐

2)

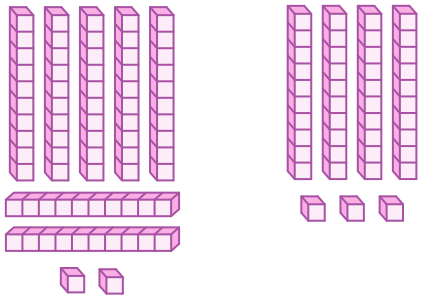

☐ + ☐ = ☐

3)

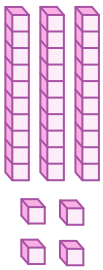

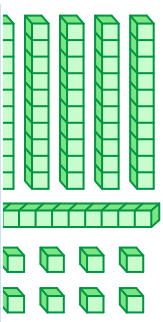

☐ + ☐ = ☐

5)

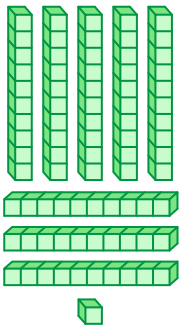

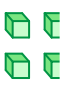

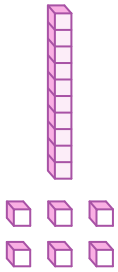

☐ + ☐ = ☐

PREVIEW

Gain complete access to the largest collection of worksheets in all subjects!

Members, please log in to download this worksheet.

Not a member? Please sign up to gain complete access.

www.mathworksheets4kids.com

7)

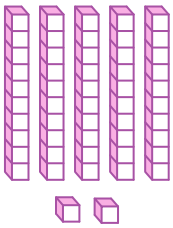

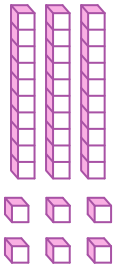

☐ + ☐ = ☐

8)

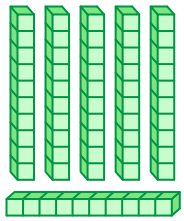

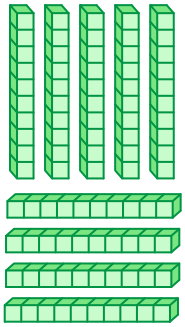

☐ + ☐ = ☐