Name : _____ Score : _____

Sheet 4

## Hundreds & Tens

How many hundreds can you form? Also find the tens that left over.

1) 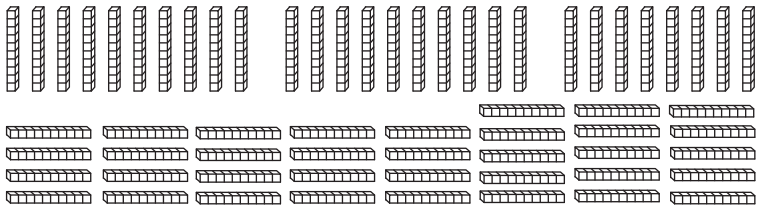

_____hundreds _____tens

2) 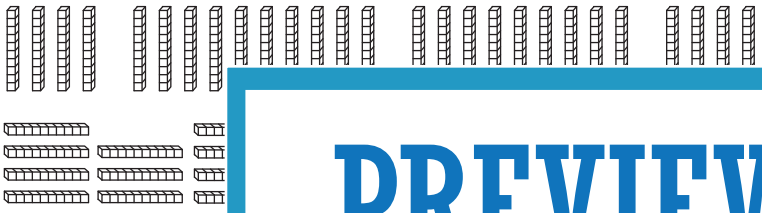

undreds _____tens

3) 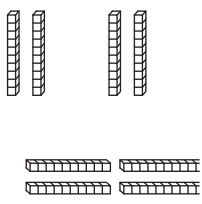

undreds _____tens

4) 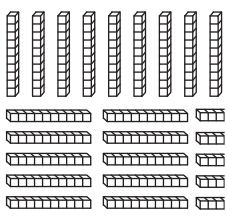

undreds _____tens

5) 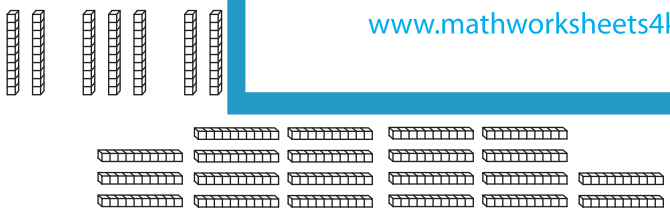

undreds _____tens

6) 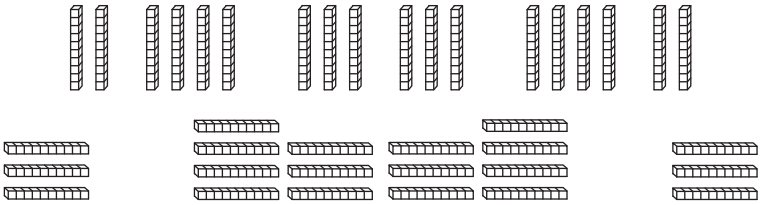

_____hundreds _____tens

PREVIEW

Gain complete access to the largest collection of worksheets in all subjects!

Members, please log in to download this worksheet.

Not a member? Please sign up to gain complete access.

www.mathworksheets4kids.com