Name : _____

Bundles of Tens and Ones

Sheet 2

Count the number of sticks using the information given below. Write how many in each set.

Bundle of Hundred	Bundle of Ten	One
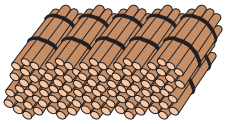	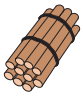	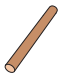

1)

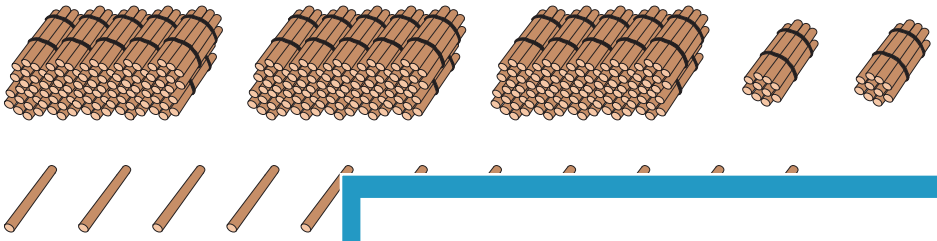

_____ hundreds

_____ tens

_____ ones

2)

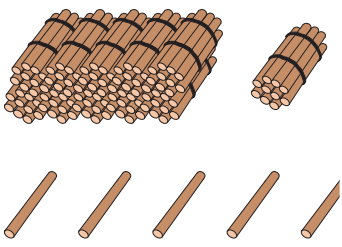

_____ hundreds

_____ tens

_____ ones

3)

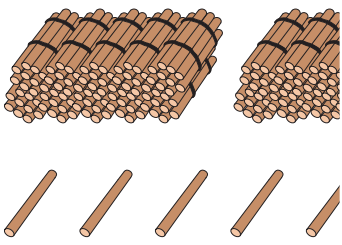

_____ hundreds

_____ tens

_____ ones

Total number of sticks =

4)

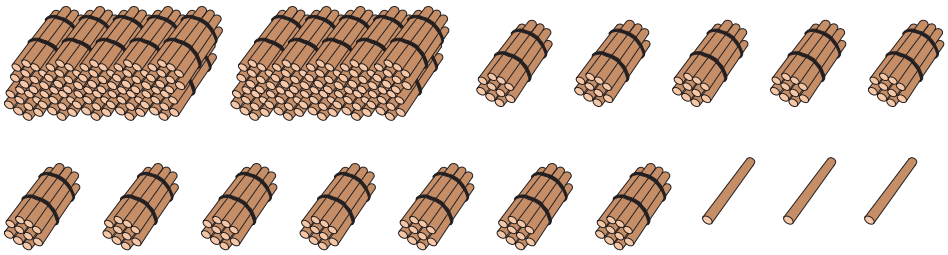

_____ hundreds

_____ tens

_____ ones

Total number of sticks =

PREVIEW

Gain complete access to the largest collection of worksheets in all subjects!

Members, please log in to download this worksheet.

Not a member? Please sign up to gain complete access.

www.mathworksheets4kids.com