Name : _____ Score : _____

Symmetry in Shapes

Sheet 1

Draw a line of symmetry on each shape.

1)

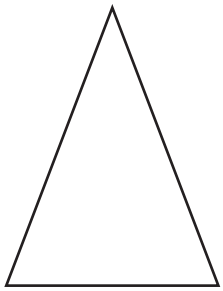

2)

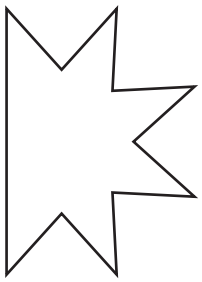

3)

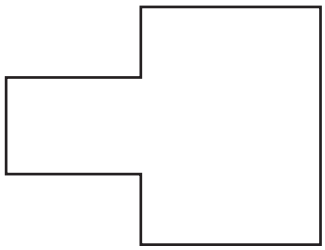

4)

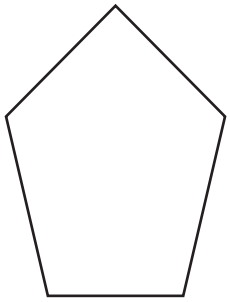

5)

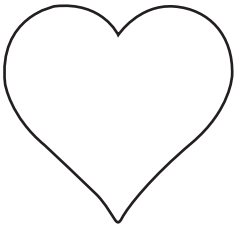

6)

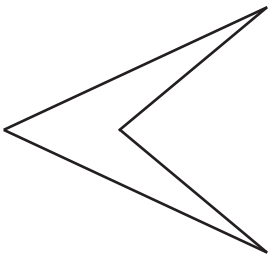

7)

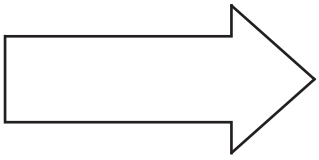

8)

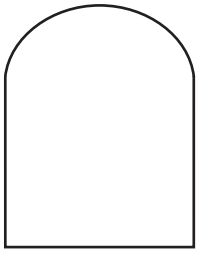