Name : _____

Circle - Area

Radius/Diameter: ES3

Find the area of each circle in terms of π.

1)

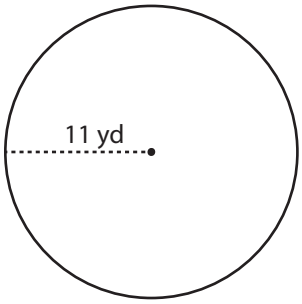

Area = _____

2)

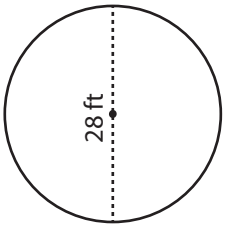

3)

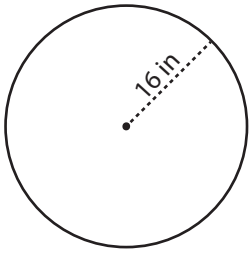

rea = _____

4)

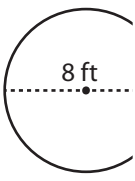

Area = _____

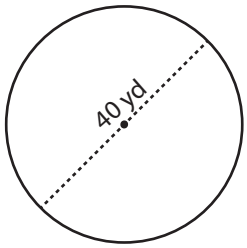

rea = _____

PREVIEW

Gain complete access to the largest collection of worksheets in all subjects!

Members, please log in to download this worksheet.

Not a member? Please sign up to gain complete access.

www.mathworksheets4kids.com

7) If the

a) 81π

8) What

a) 900π in^2 b) 60π in^2 c) 225π in^2 d) 125π in^2

9)

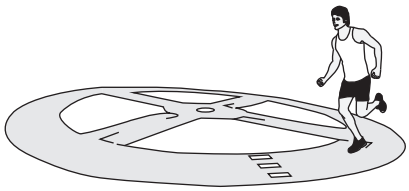

Steven jogs around a circular field with a diameter of 70 yd. Find the area of the field in terms of π.

Area = _____